Lesson Super Algebra Logic design Created by a student for a student

Name _____

Directions: Create your logic and values for each symbol problem listed below.

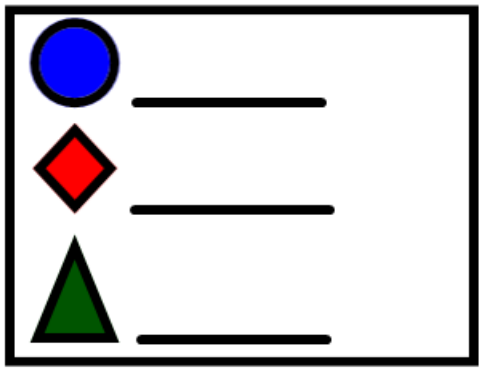

1

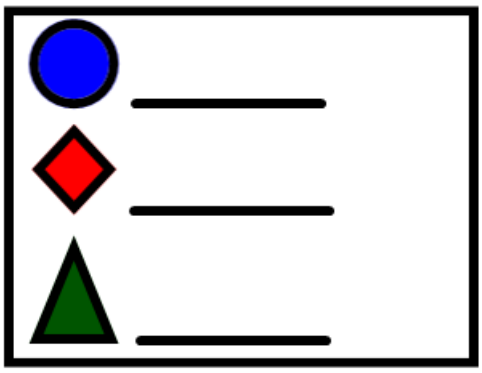

2

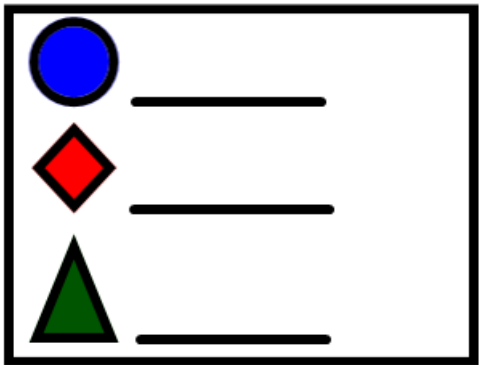

3

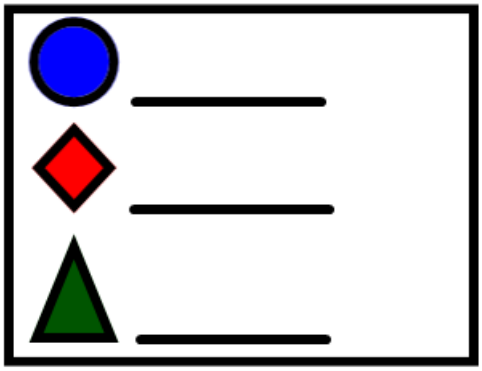

4
