Lesson C Addition PUZZLE Larger numbers

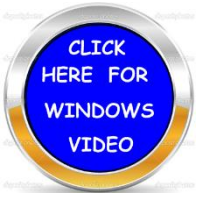

Name _____

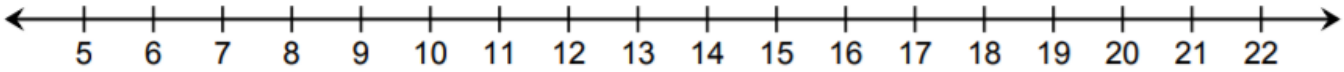

Directions: Click on the video button to solve this puzzle. Use the clues to solve each addition puzzle. To find the correct number, cross out the answer to each clue in the square. Your answer will be the number that is left.

5	6	7
8	9	10
11	12	13

1) It's not 5 + 3 or 8 + 4

It's not 4 + 1 or 8 + 1

It's not 12 + 1 or 5 + 2

It's not 9 + 2 or 6 + 4

What is the number ? ____

14	15	16
17	18	19
20	21	22

2) It's not 10 + 5 or 7 + 7

It's not 12 + 4 or 10 + 10

It's not 10 + 7 or 14 + 4

It's not 20 + 2 or 16 + 3

What is the number ? ____