Lesson 4 Money

Name _____

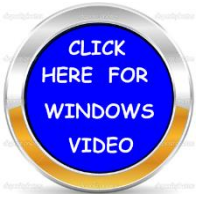

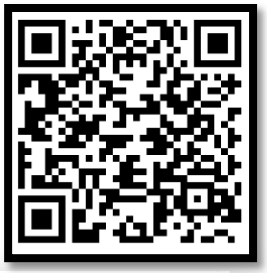

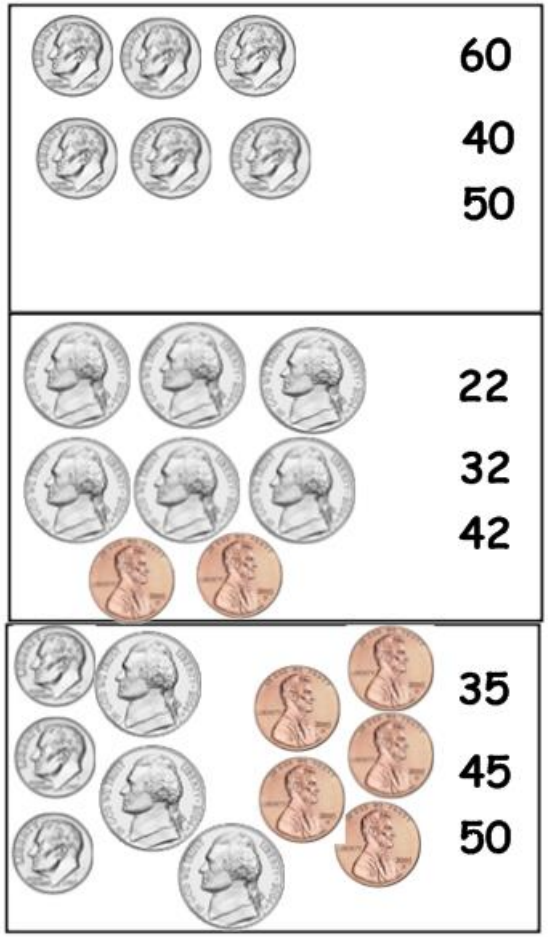

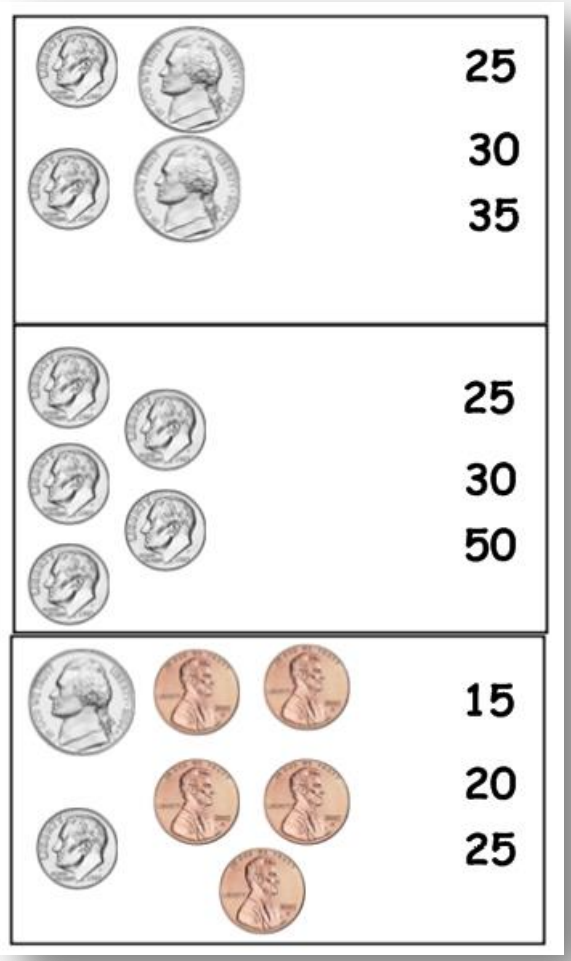

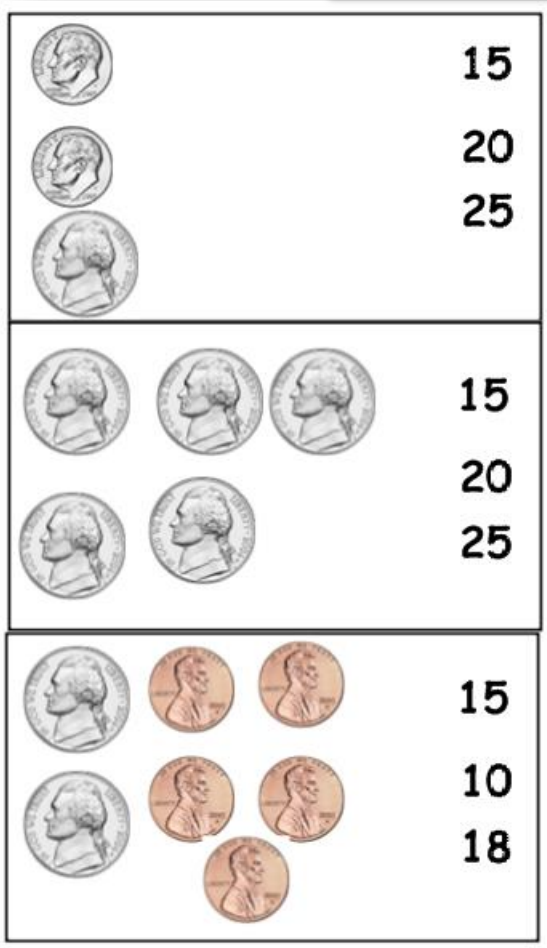

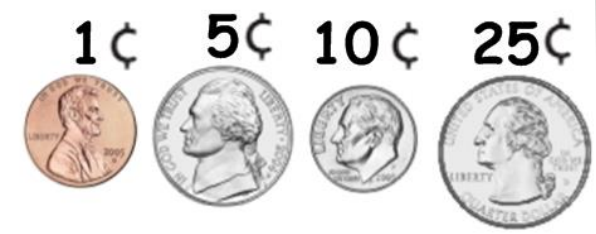

Directions: Click the button or scan the QR Code to play the video. You need to place a circle around the total for the coins that are listed in each cell. The video will provide instructions and the answers.