Lesson 1 Toy Store

Name _____

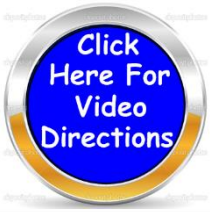

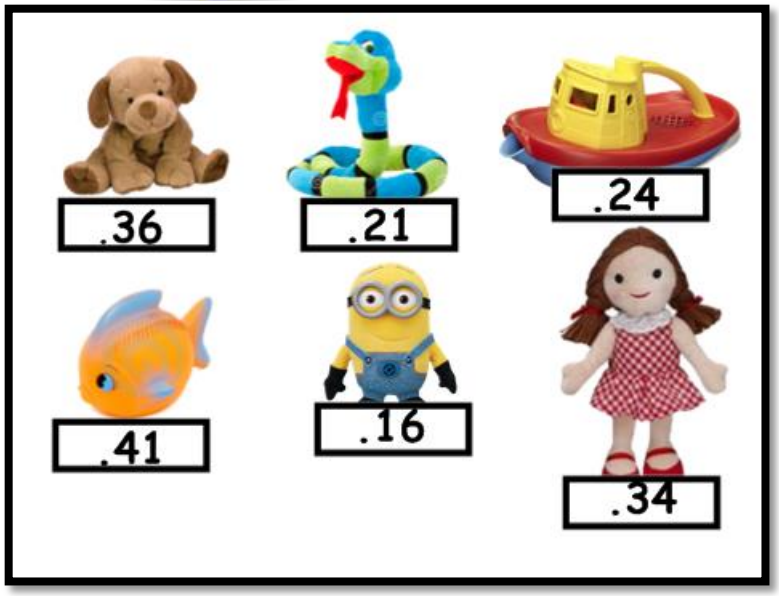

Directions:
Click on the button or scan in the QR Code to play the video for this lesson. You are to look at the price of each toy and then place the number of each coin below the coin selected. You total money must equal the last column number.

Items	Dime- .10	Nickel- .05	Penny - .01	Total
Items to buy at the Toy Store	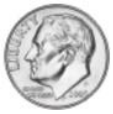	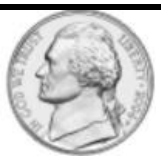	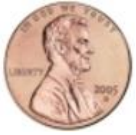	
Puppy				.36
Snake				.21
Boat				.24
Fish				.41
Minion				.16
Doll				.34