Lesson 2 Toy Store

Name _____

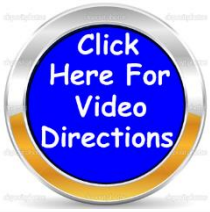

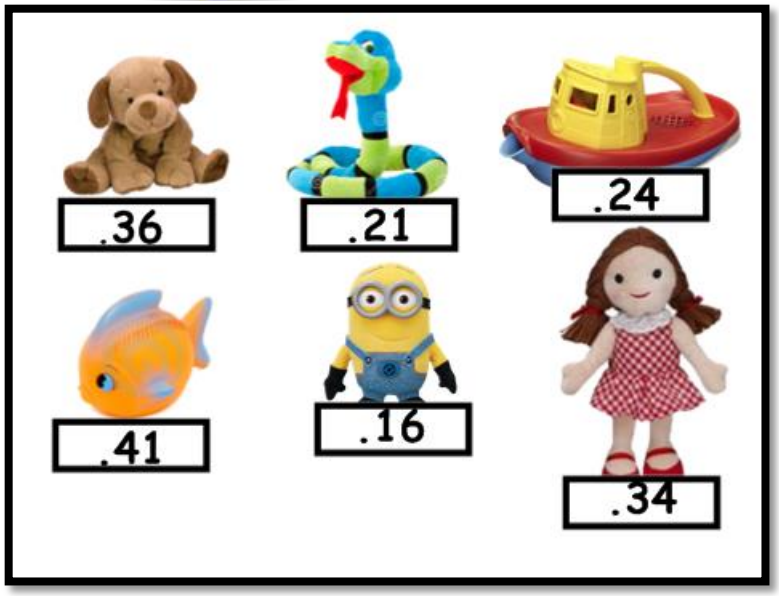

Directions:
Click on the button or scan in the QR Code to play the video for this lesson. You are to look at the price of each toy and then place the number of coins below the coin selected. Place the total amount of money in the last column.

Items	Quarter- .25	Dime- .10	Nickel- .05	Penny - .01	Total
Items to buy at the Toy Store	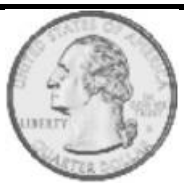	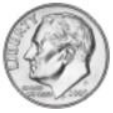	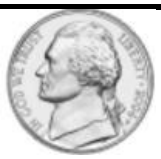	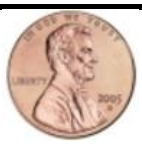	
Puppy					
Snake					
Boat					
Fish					
Minion					
Doll					