Lesson 3 Place Value

Name _____

Darken in the correct answer for each problem.
Scan the QR Code to check your answers

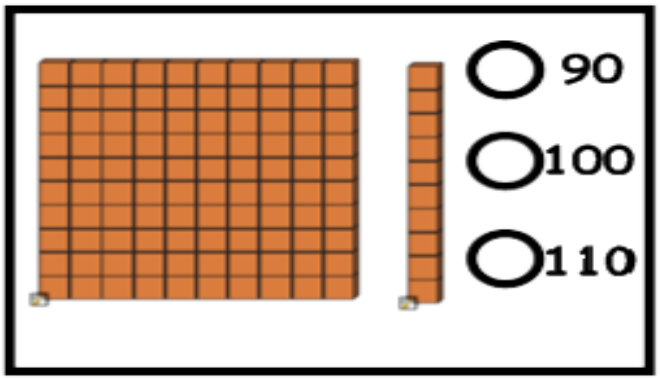

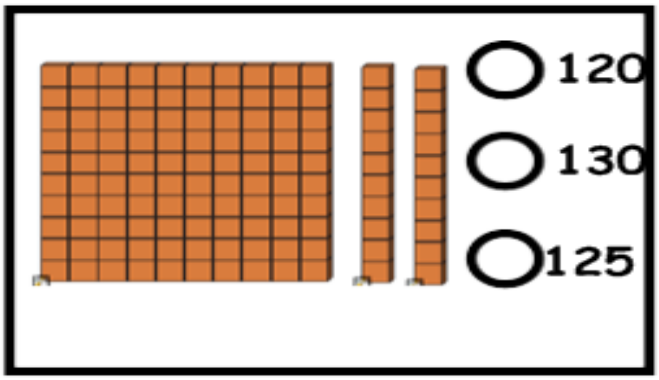

○ 90
○ 100
○ 110

○ 120
○ 130
○ 125

1

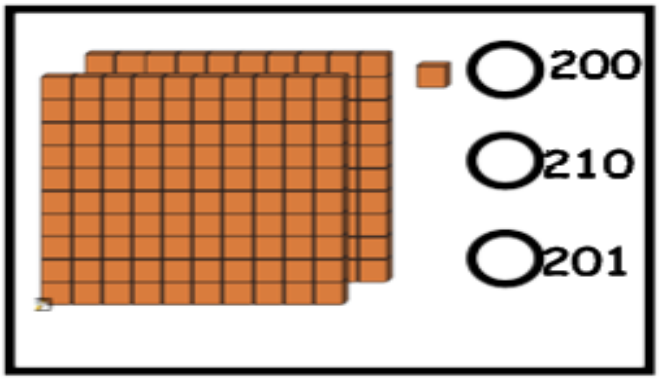

○ 200
○ 210
○ 201

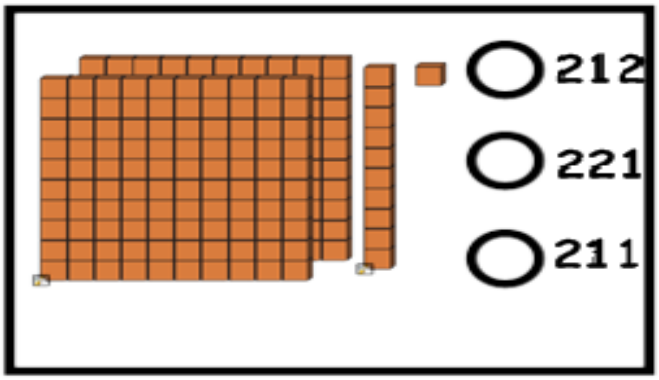

○ 212
○ 221
○ 211

2

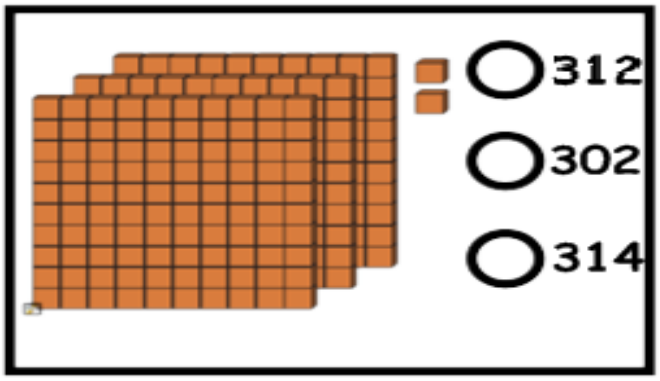

○ 312
○ 302
○ 314

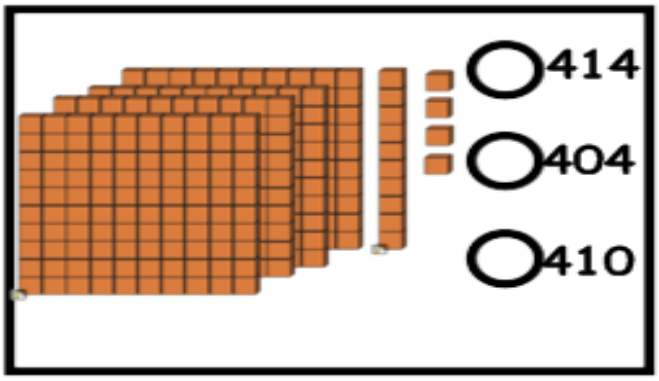

○ 414
○ 404
○ 410

3

6 hundreds
2 tens
9 ones

○ 619
○ 629
○ 692

9 hundreds
8 tens
1 ones

○ 981
○ 918
○ 891

4