LESSON 18 MATH PICTURE PUZZLE NAME _____

UPPER LEVEL THINKING! NAVY & SEAL TEAM

CLICK HERE for WINDOWS or MAC VIDEO

Directions: You must pay close attention to details. This lesson will provide you that opportunity. Figure out the value at the end of both problems. In the space provided place the value. You may click on the video to provide you with the answers

Problem A

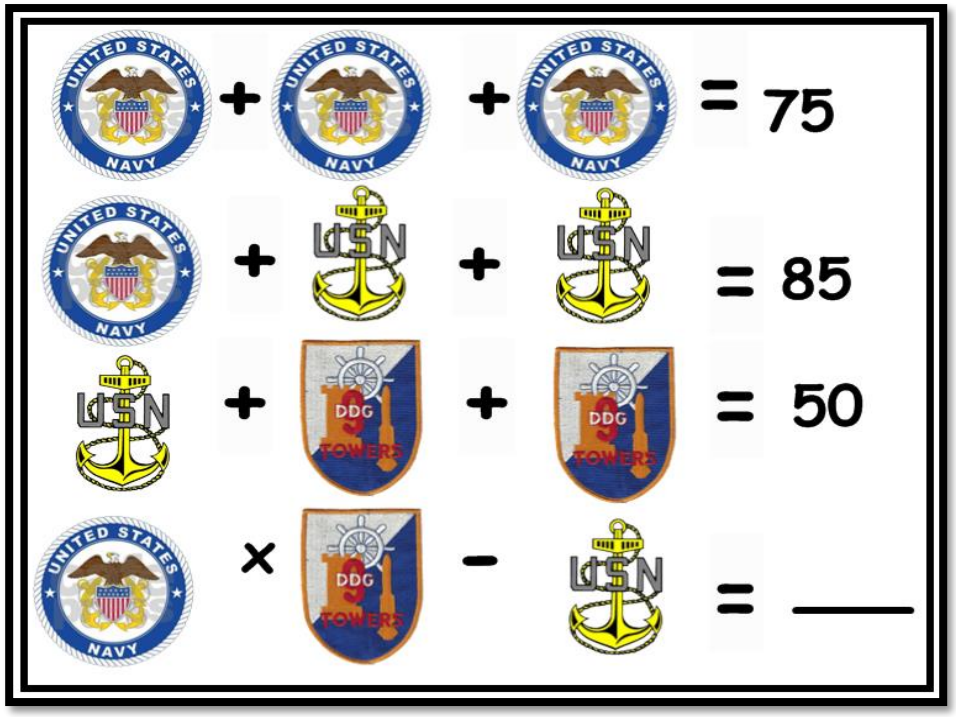

Problem B

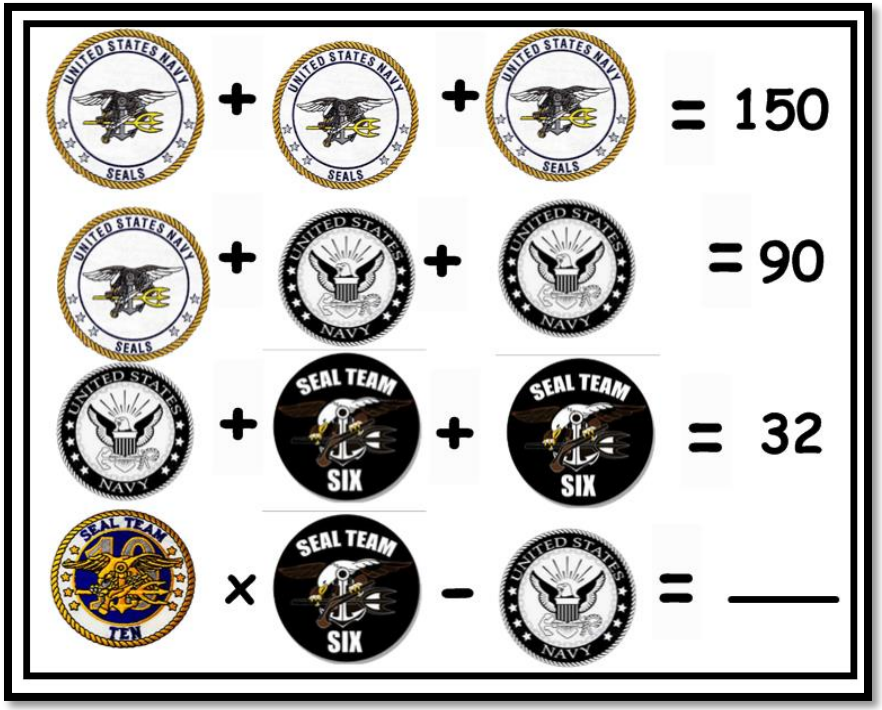

Working area