LESSON AB MATH PICTURE PUZZLE NAME _____

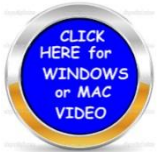

Directions: In the space provided write in the correct answers. You may click on the video to provide you with the answers

1

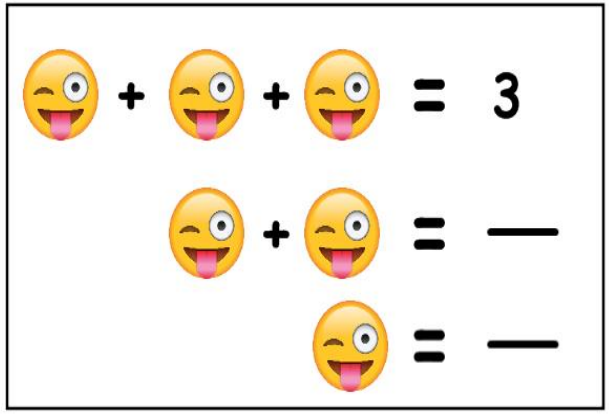

2

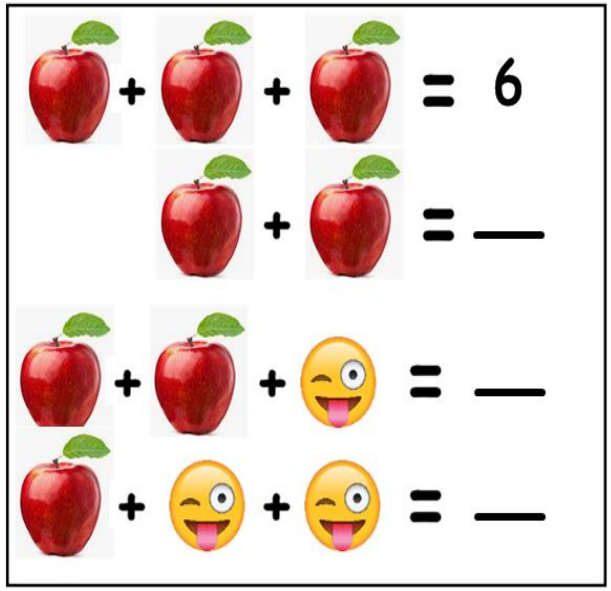

3

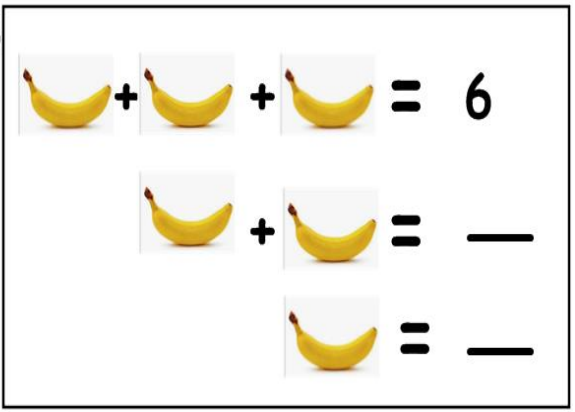

4

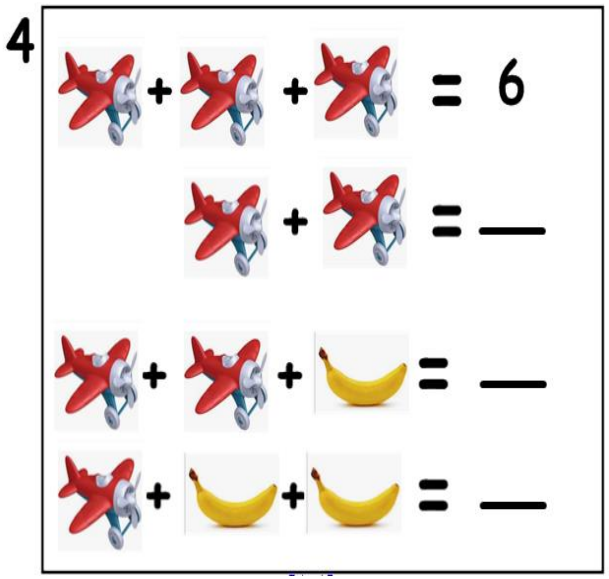

5

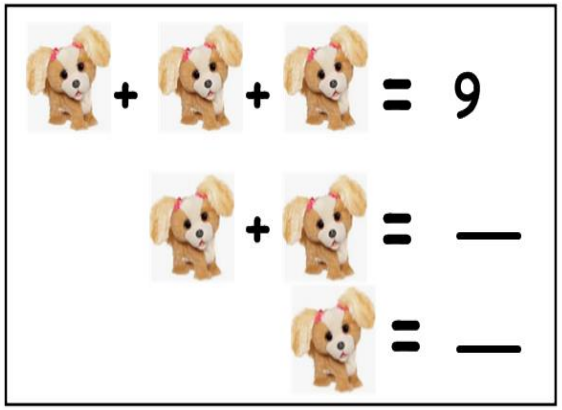

6

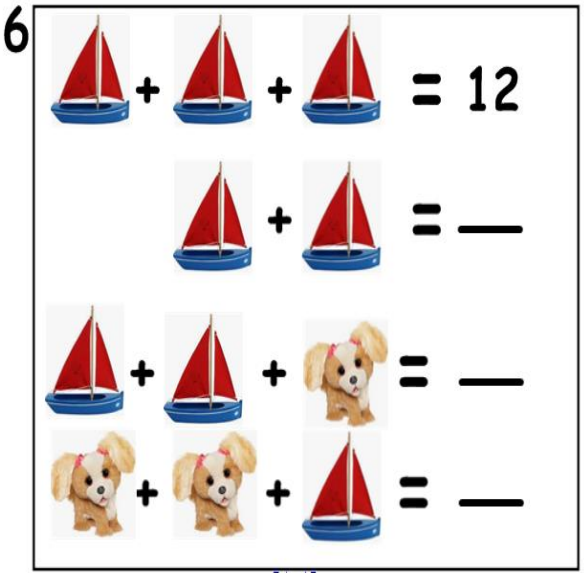