NAME _____ **Lesson D**

MATH PICTURE PUZZLES Directions: determine the answer for each picture puzzle place in the space provided. You must look carefully at each picture to determine the correct answer!

A

1.) 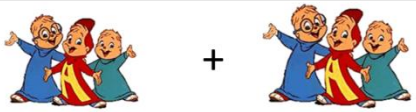 = 6

2.) 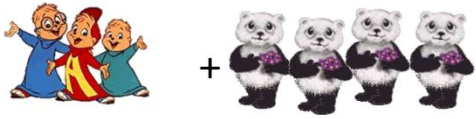 = 7

3.) 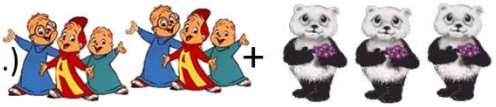 = _____

Write your answers on your

B

1.) 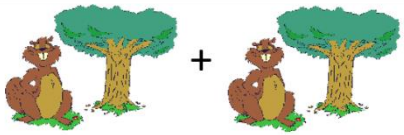 = 4

2.) 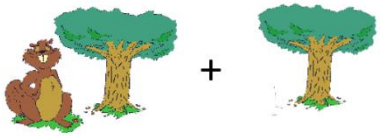 = 3

3.) 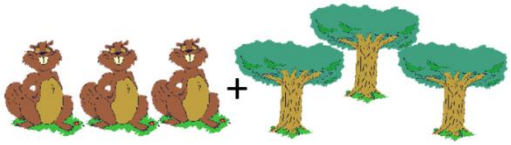 = _____

Write your answers on your

C

1.) 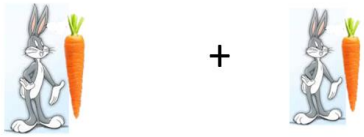 = 4

2.) 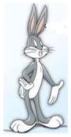 = 3

3.) 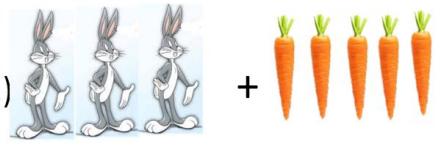 = _____

Write your answers on your

D

1.) 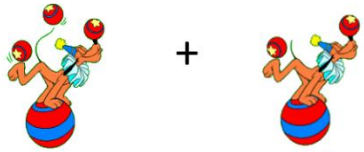 = 5

2.) 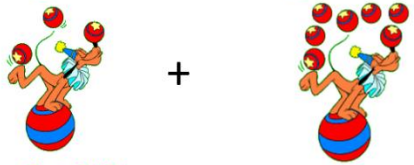 = 10

3.) 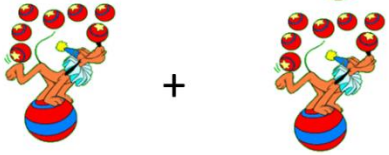 = _____

Write your answers on your