LESSON 1 ADDITION 20 FRAME NAME _____

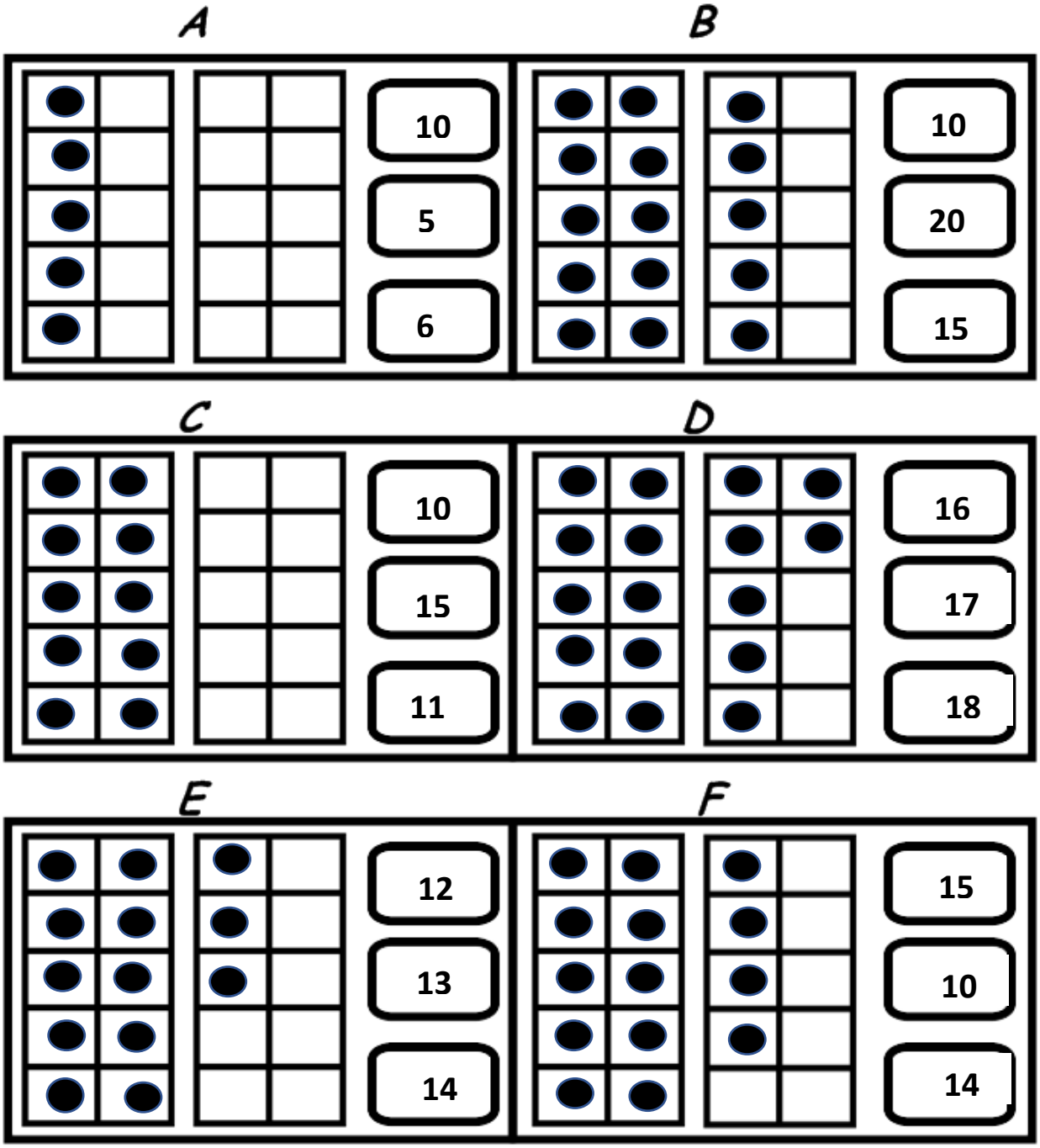

PLEASE COUNT THE NUMBER OF DIRK CIRCLES IN EACH PROBLEM AND FIND THE TOTAL NUMBER TO THE RIGHT AND PLACE A CIRCLE AROUND IT.