LESSON 4 ADDITION 20 FRAME NAME _____

PLEASE COUNT THE NUMBER OF DIRK CIRCLES IN EACH PROBLEM AND FIND THE TOTAL NUMBER TO THE RIGHT AND PLACE A CIRCLE AROUND IT.

A

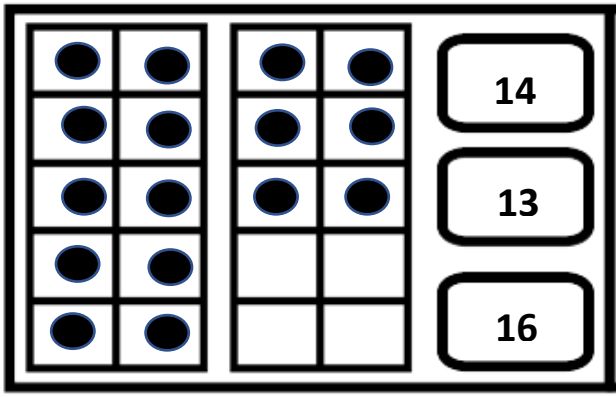

14

13

16

B

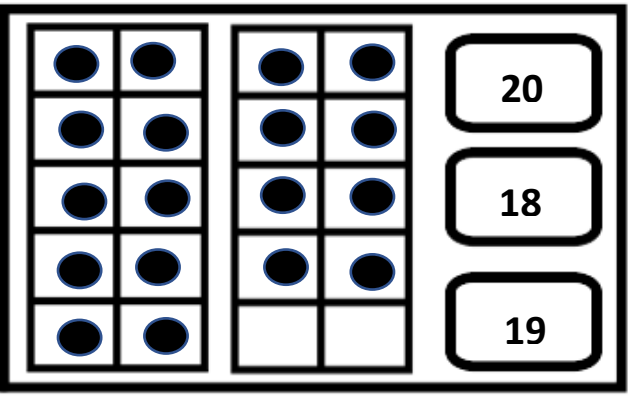

20

18

19

C

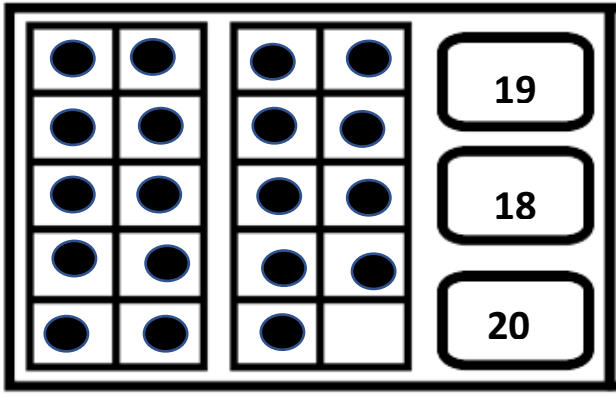

19

18

20

D

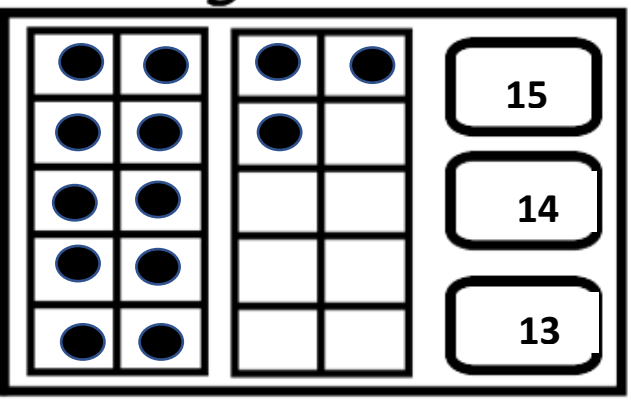

15

14

13

E

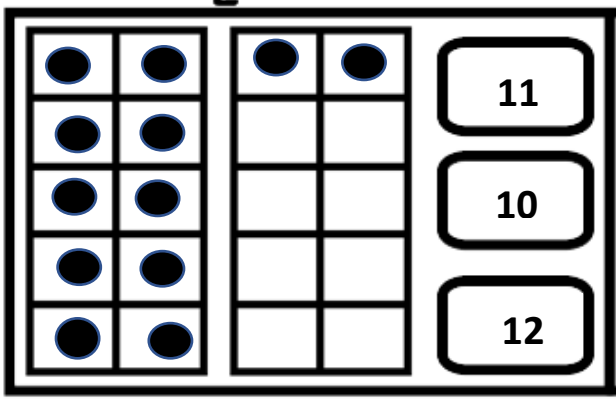

11

10

12

F

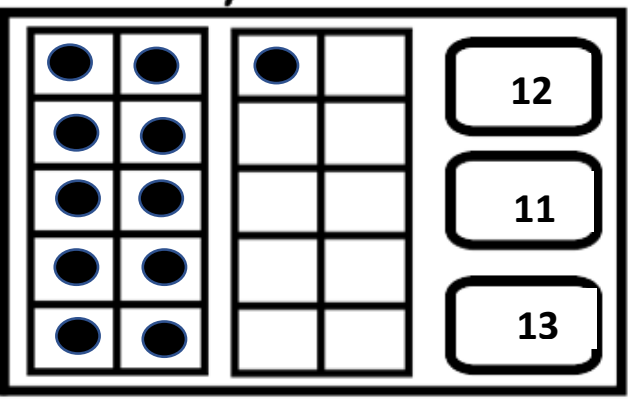

12

11

13