Lesson 4 Writing Inequalities

Name _____

Directions:
Use the number line to express the inequality.
Draw a line for each problem listed below.
Scan the QR Code to check your answers.

1)

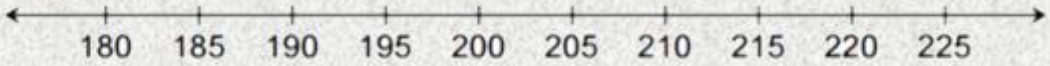

$X \geq 195$

2)

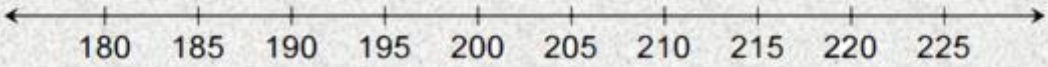

$X \leq 220$

3)

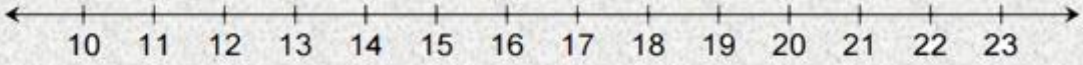

$X > 16$

4)

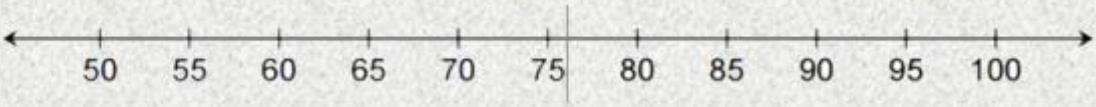

$X > 75$

5)

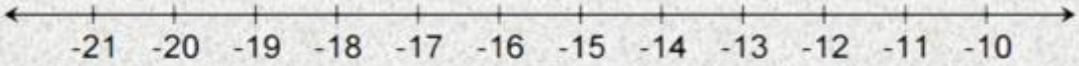

$X \leq -15$

6)

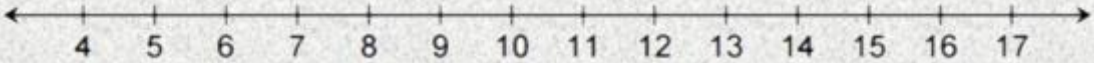

$X \leq 11$