Lesson 5 Writing Inequalities

Name _____

Directions:
Use the number line to express the inequality.
Draw a line for each problem listed below.
Scan the QR Code to check your answers.

1)

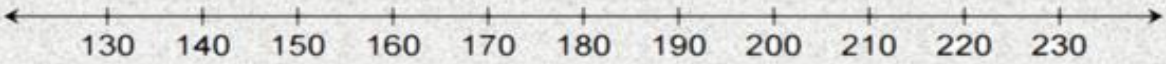

$X \leq 180$

2)

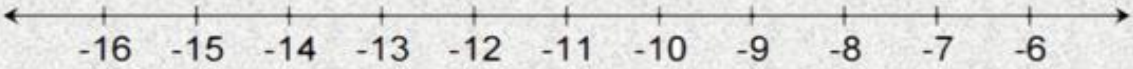

$X \geq -11$

3)

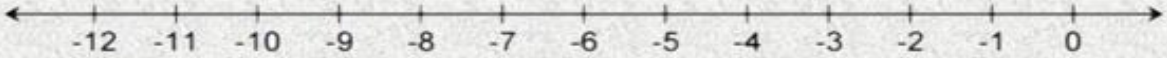

$X < -6$

4)

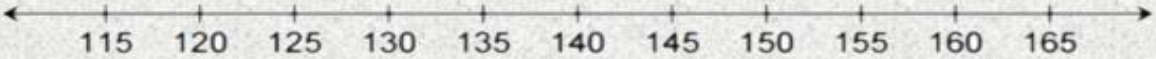

$X < 145$

5)

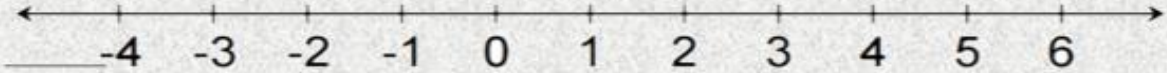

$X \geq 1$

6)

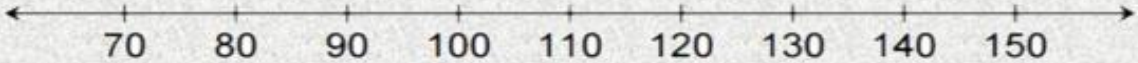

$X \geq 100$