Name _____

Number Bond Lesson 30B for number up to 30

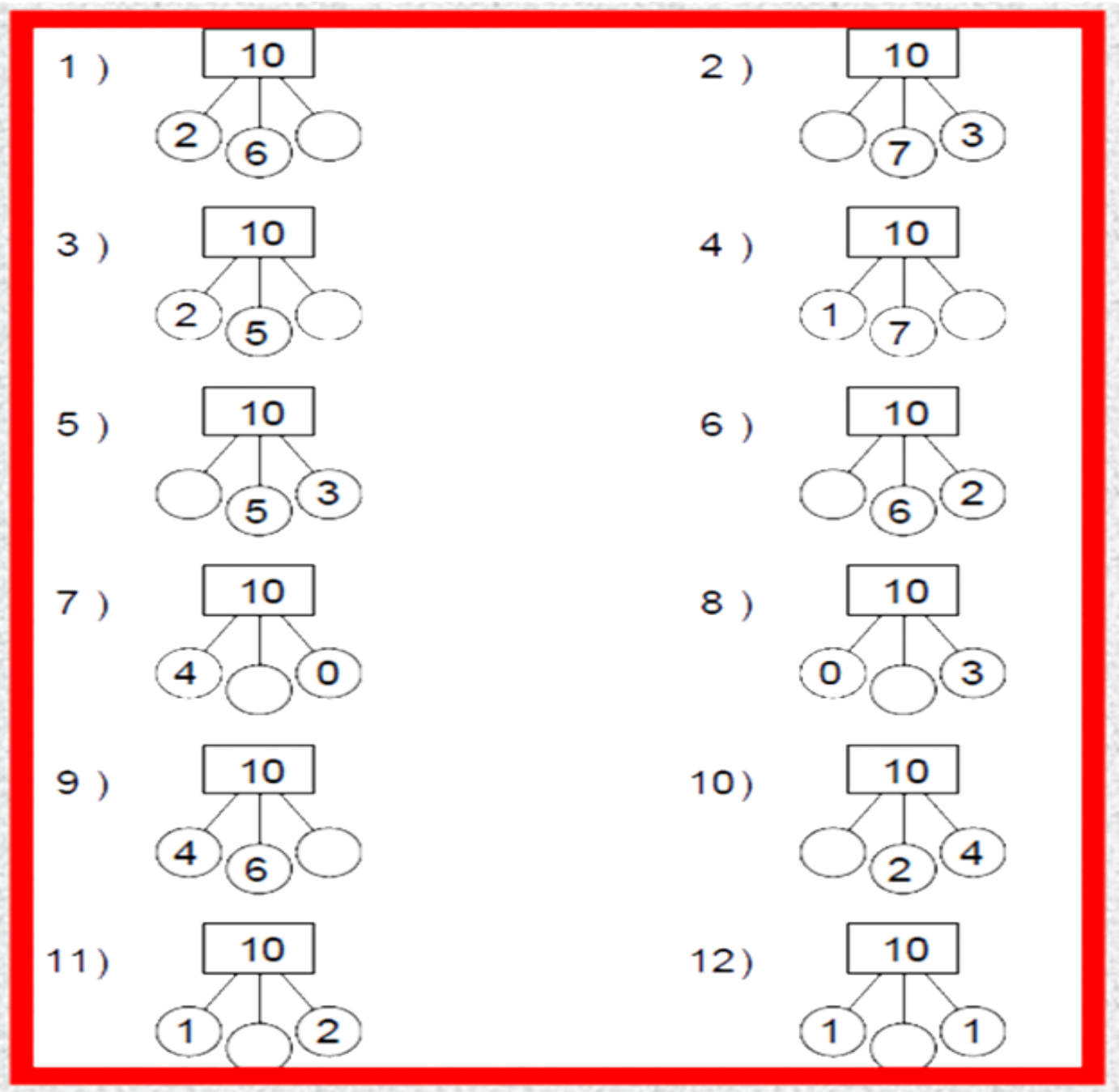

Directions:

Find the numbers missing. Check your work by scanning in the QR Code above.