Lesson 4 Telling Time by the Quarter Hours

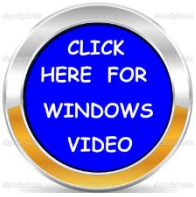

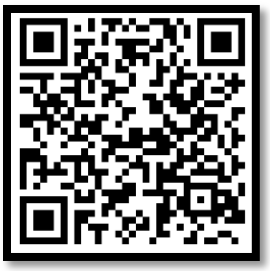

Name _____

Directions:
Scan the QR Code listed above for the video instructions
Write the time shown on each clock face below the face.

1.

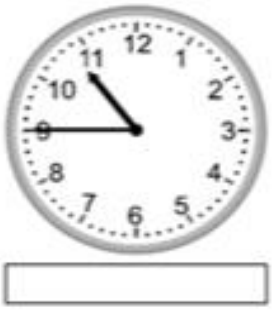

2.

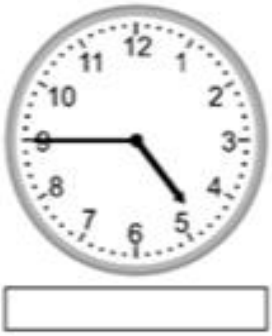

3.

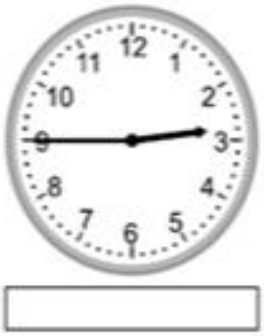

4.

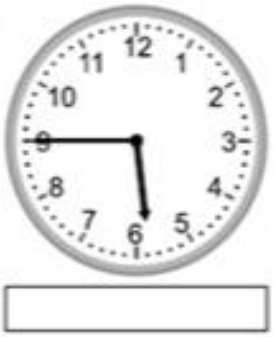

5.

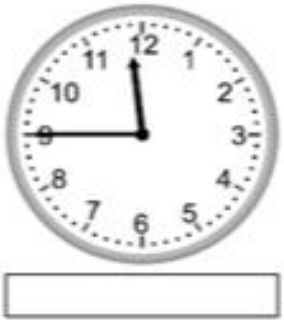

6.

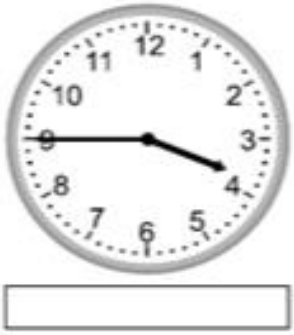

7.

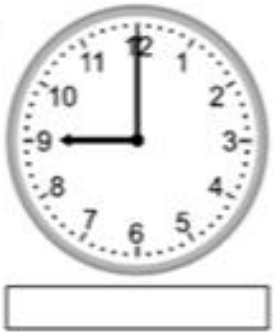

8.

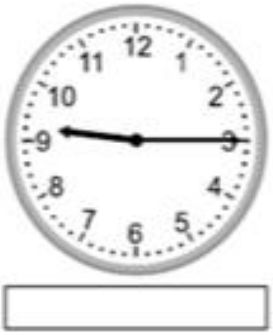

9.

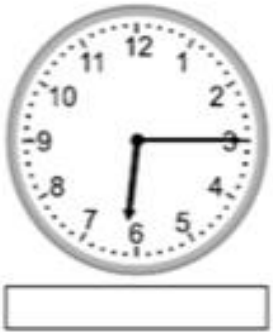