Lesson 9 Time Zone Difference in USA

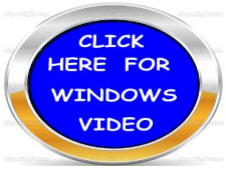

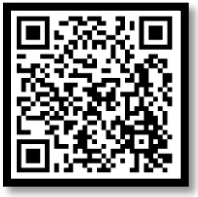

Name _____

Directions: Click on the video button or scan in the QR Code to obtain the video directions. The video will provide complete directions for this lesson. You will also pause the video when told to allowing you to complete the lesson. Continue playing the video and you will be provided with the answers. You will discover a Time Zone map listed below to help with the questions.

The numbers after the time zones represent the difference between them and Greenwich meridian which is Zero and runs through London England. This is the number that is the different between each time zone. Example California is two hours behind Central time. Hawaii is 4 hours behind Central time.

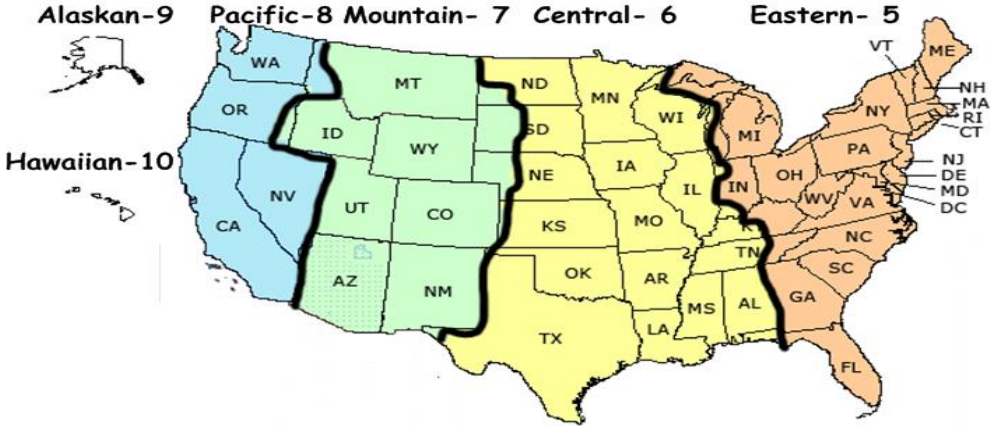

1).

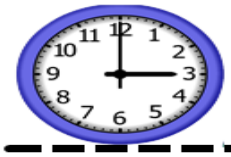

If Penny lives in Ohio and sends out an text message on her phone to her friends in California at 3:00 am. What is the time they may read it?

Other Time Zone

2).

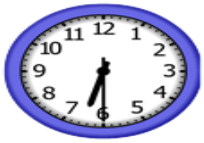

If it is 6:30 in New York what time is it in Alaska?

Other Time Zone

3).

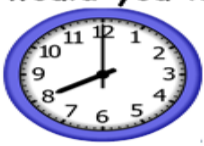

If you are flying from Chicago IL. to San Francisco CA. and your flight left at 8:00 a.m. that morning and it was a two hour flight. What time would you land in San Francisco?

Other Time Zone

4).

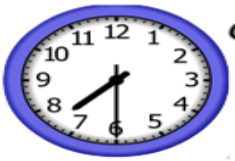

If you flew from San Diego CA. to New York City NY. on a 6 hour flight, and you left at 7:30 pm. What time will it be in New York City when you land?

Other Time Zone