Lesson 6 Dots -- Subtilizing

Name _____

Directions:
As quickly as you can write down the number of dots for each column and row, in the spaces provided.

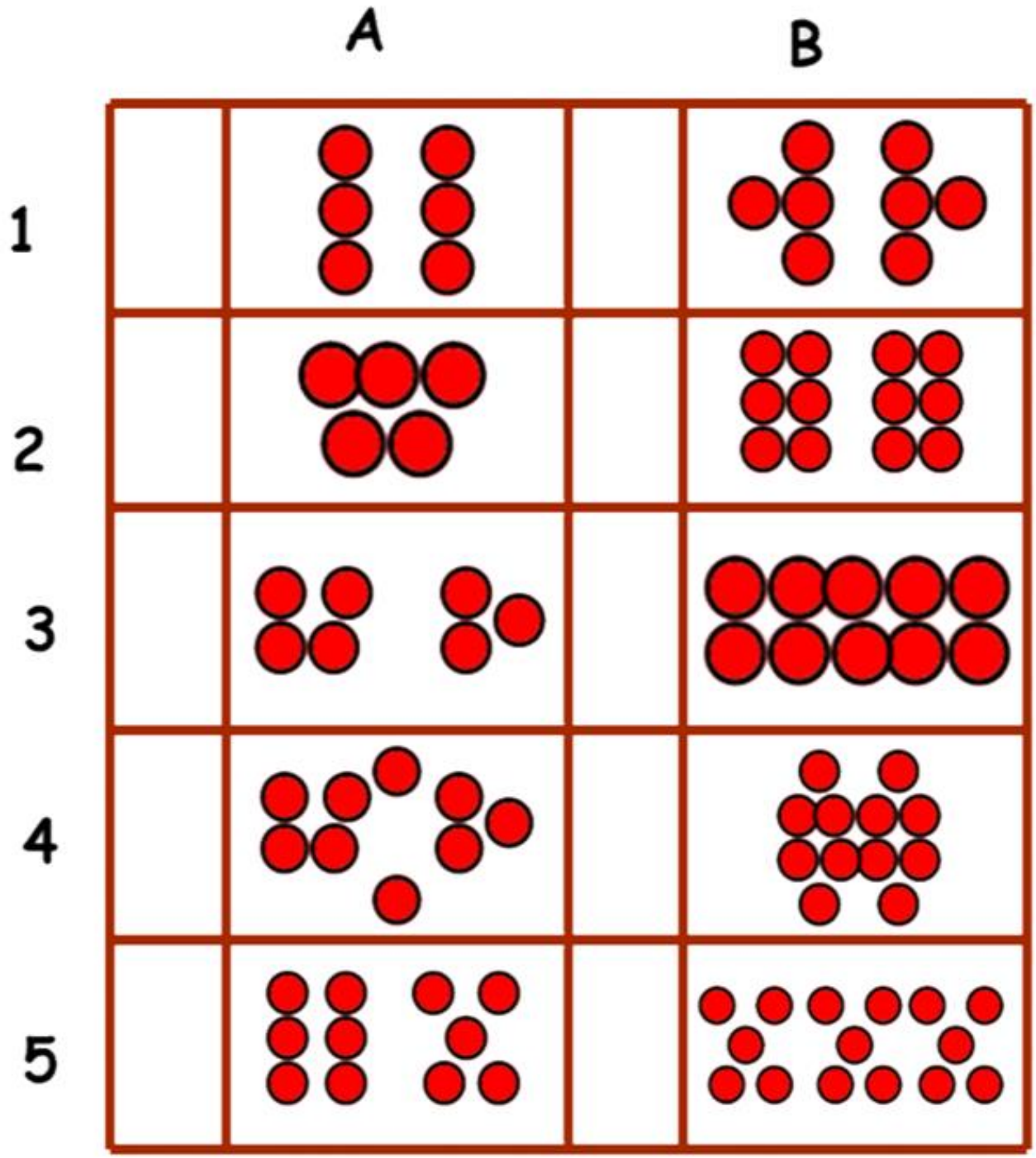

Scan the QR code then click open to check your answers.