PRE-SCHOOL MATH LESSON LESSION 4

NAME_____

Place a Circle around the number showing the correct number of CIRCLES on the left.

1	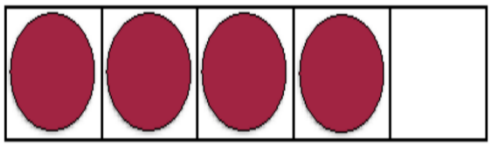	1 4 3 2 5
2	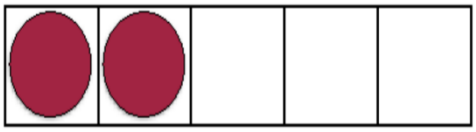	1 4 3 2 5
3	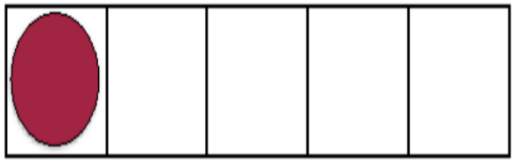	1 4 3 2 5
4	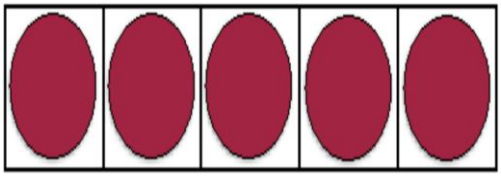	1 4 3 2 5
5	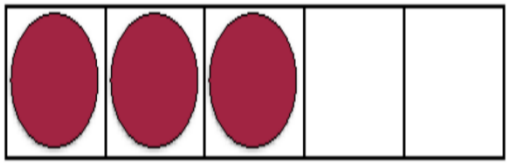	1 4 3 2 5