PRE-SCHOOL MATH LESSON LESSION 7

NAME_____

Place a Circle around the number showing the correct number of dots on the top.

1	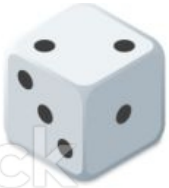	1 4 3 2 5 6
2	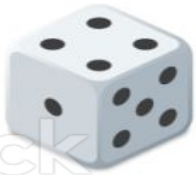	1 4 3 2 5 6
3	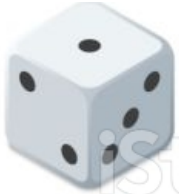	1 4 3 2 5 6
4	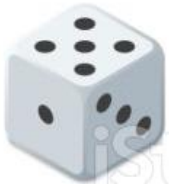	1 4 3 2 5 6
5	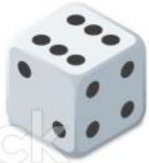	1 4 3 2 5 6
6	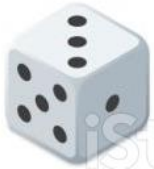	1 4 3 2 5 6