Converting Capacity USA

Lesson C Name _____

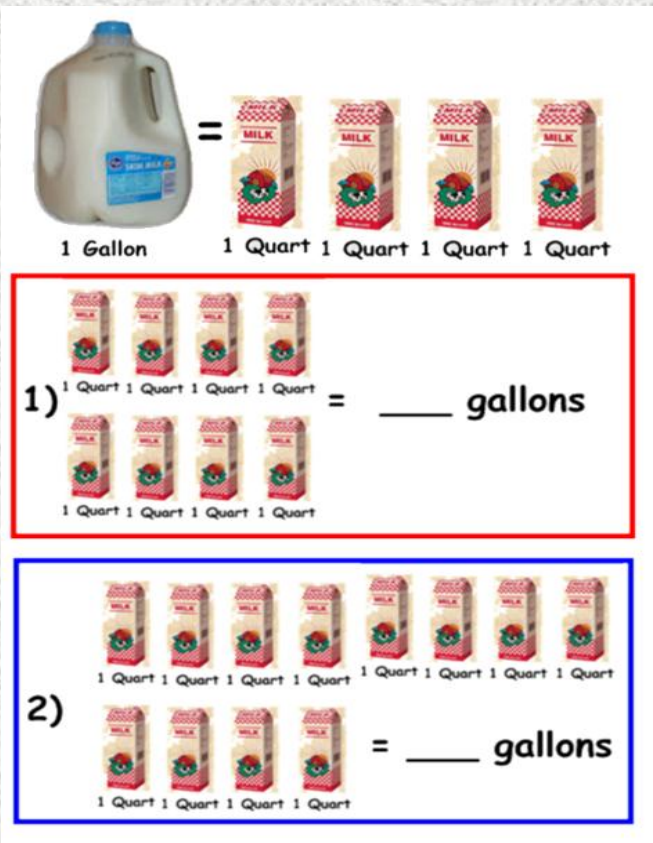

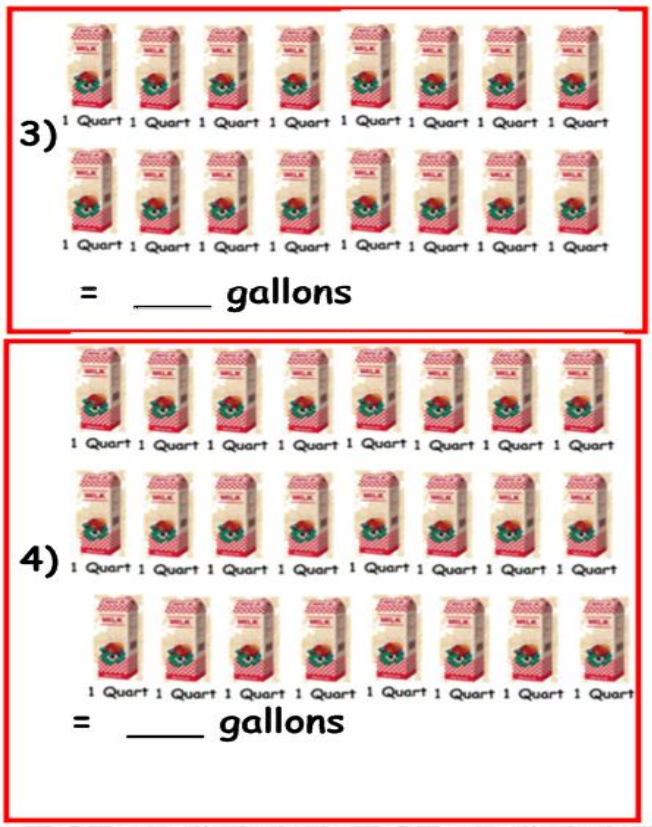

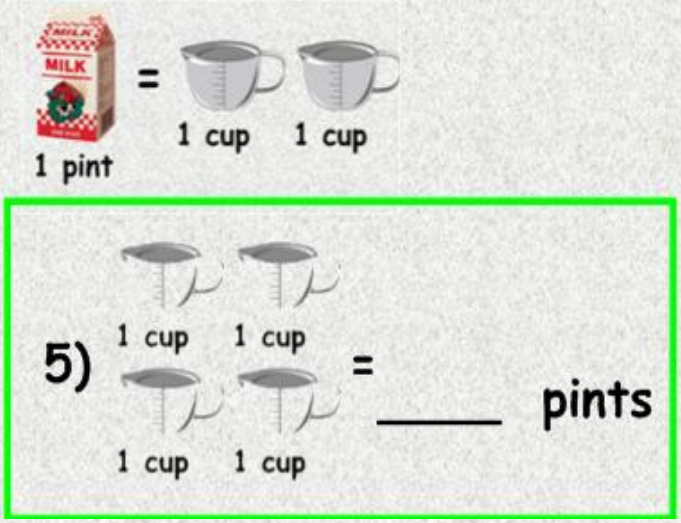

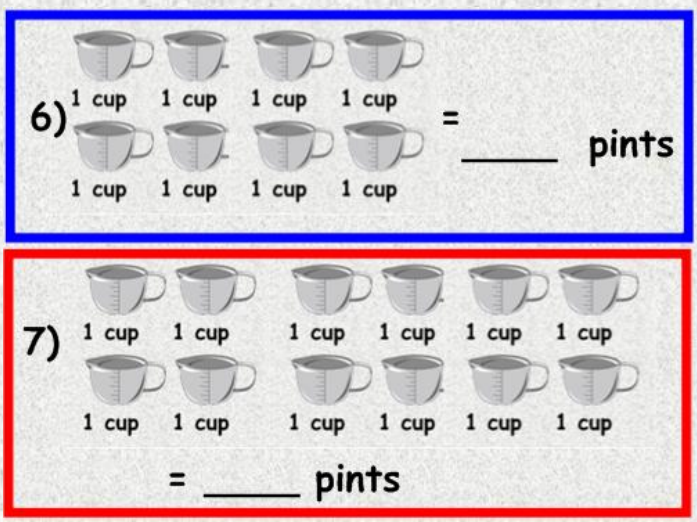

- **Convert all measurements listed below.**
- **Scan in the QR code to check your work**
- **Use math to determine the answers**
  (Addition - Division – Multiplication)