Converting Capacity USA

Lesson C Name _____

Click on the video button for directions and answers

- **Convert all measurements listed below.**
- **Scan in the QR code to check your work**
- **Use math to determine the answers**
  (Addition - Division – Multiplication)

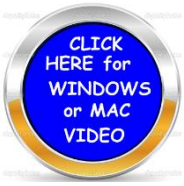

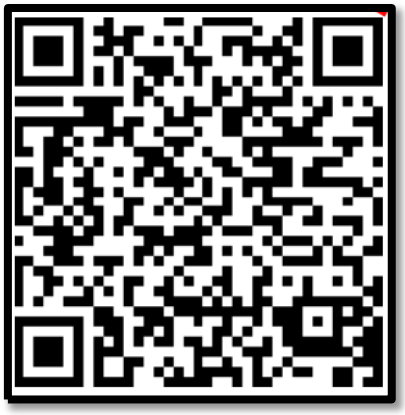

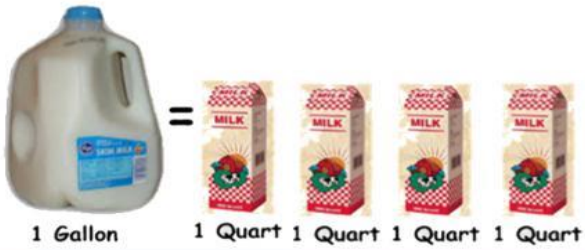

1) 1 Quart 1 Quart 1 Quart 1 Quart 1 Quart 1 Quart 1 Quart 1 Quart = ____ gallons

2) 1 Quart 1 Quart 1 Quart 1 Quart 1 Quart 1 Quart 1 Quart 1 Quart 1 Quart 1 Quart 1 Quart 1 Quart = ____ gallons

3) 1 Quart 1 Quart 1 Quart 1 Quart 1 Quart 1 Quart 1 Quart 1 Quart 1 Quart 1 Quart 1 Quart 1 Quart 1 Quart 1 Quart 1 Quart 1 Quart = ____ gallons

4)

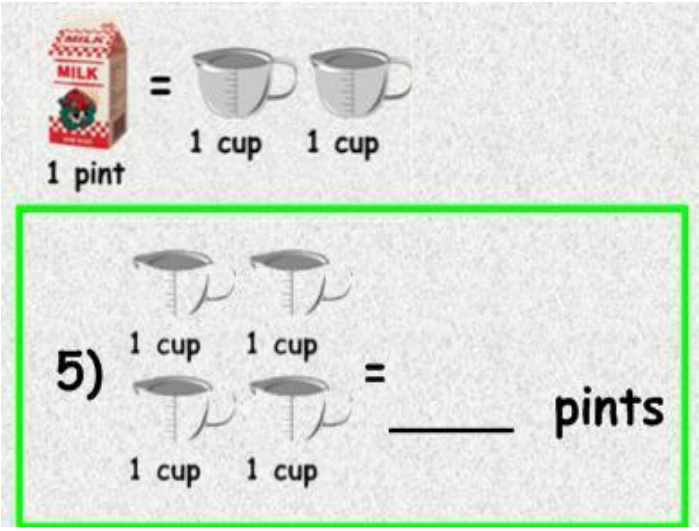

1 Quart 1 Quart 1 Quart 1 Quart 1 Quart 1 Quart 1 Quart 1 Quart 1 Quart 1 Quart 1 Quart 1 Quart 1 Quart 1 Quart 1 Quart 1 Quart = ____ gallons

6) 1 cup 1 cup 1 cup 1 cup 1 cup 1 cup 1 cup 1 cup = _____ pints

7) 1 cup 1 cup 1 cup 1 cup 1 cup 1 cup 1 cup 1 cup 1 cup 1 cup 1 cup 1 cup = _____ pints