Lattice Multiplication 4 X 2

Lesson 4 Name _____

1. **Complete the lessons listed below.**
2. **When finished scan in the QR code to see if you are correct.**

1)

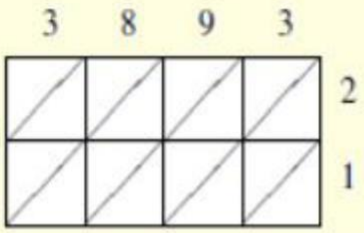

$3893 \times 21 =$ _____

2)

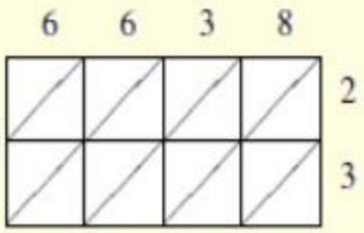

$6638 \times 23 =$ _____

3)

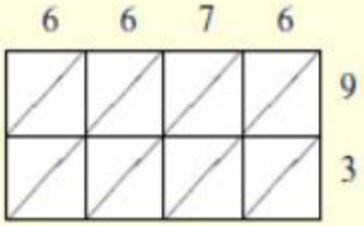

$6676 \times 93 =$ _____

4)

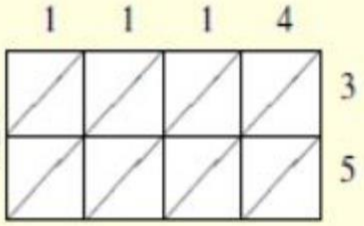

$1114 \times 35 =$ _____

5)

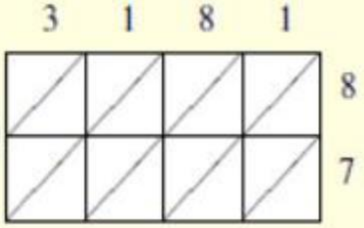

$3181 \times 87 =$ _____

6)

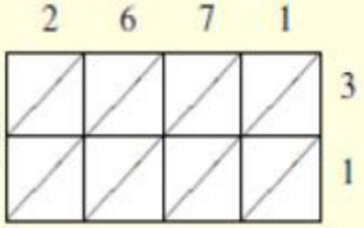

$2671 \times 31 =$ _____