Lattice Multiplication 4 X 3

Lesson 4 Name _____

1. **Complete the lessons listed below.**
2. **When finished scan in the QR code to see if you are correct.**

1)

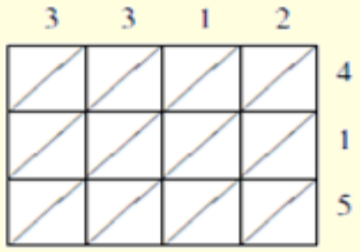

$3312 \times 415 =$ _____

2)

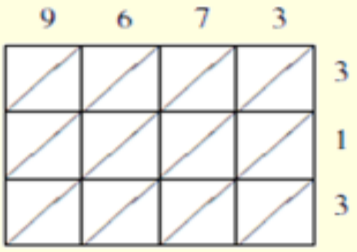

$9673 \times 313 =$ _____

3)

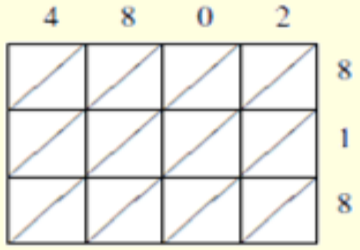

$4802 \times 818 =$ _____

4)

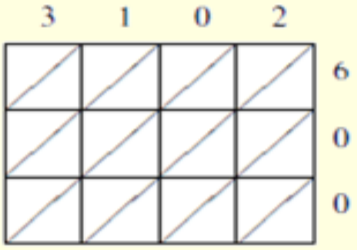

$3102 \times 600 =$ _____

5)

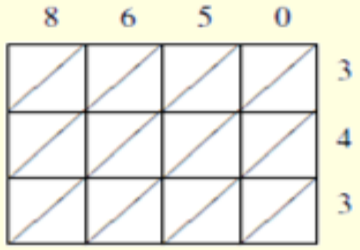

$8650 \times 343 =$ _____

6)

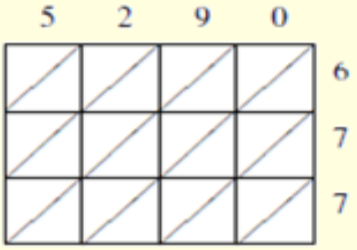

$5290 \times 677 =$ _____