Measurement - Ruler

LESSON 5 Name _____

1. **Write down the measurement of each problem**
2. **1 inch – ¼ inch – 1/8 inch –1/16 inch**
3. **Scan the QR Code when done**

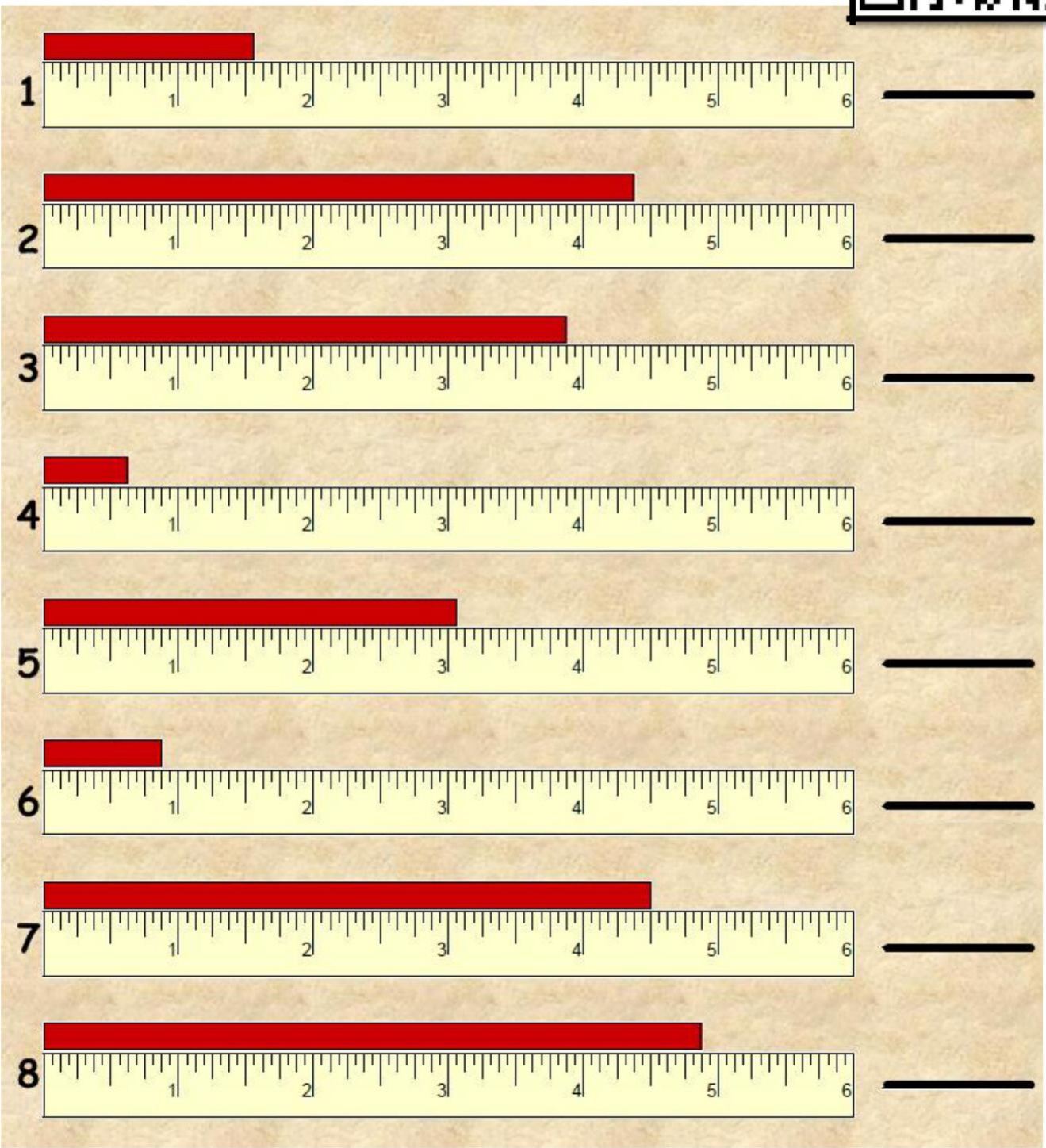