Measurement - Ruler

LESSON 7 Name _____

1.

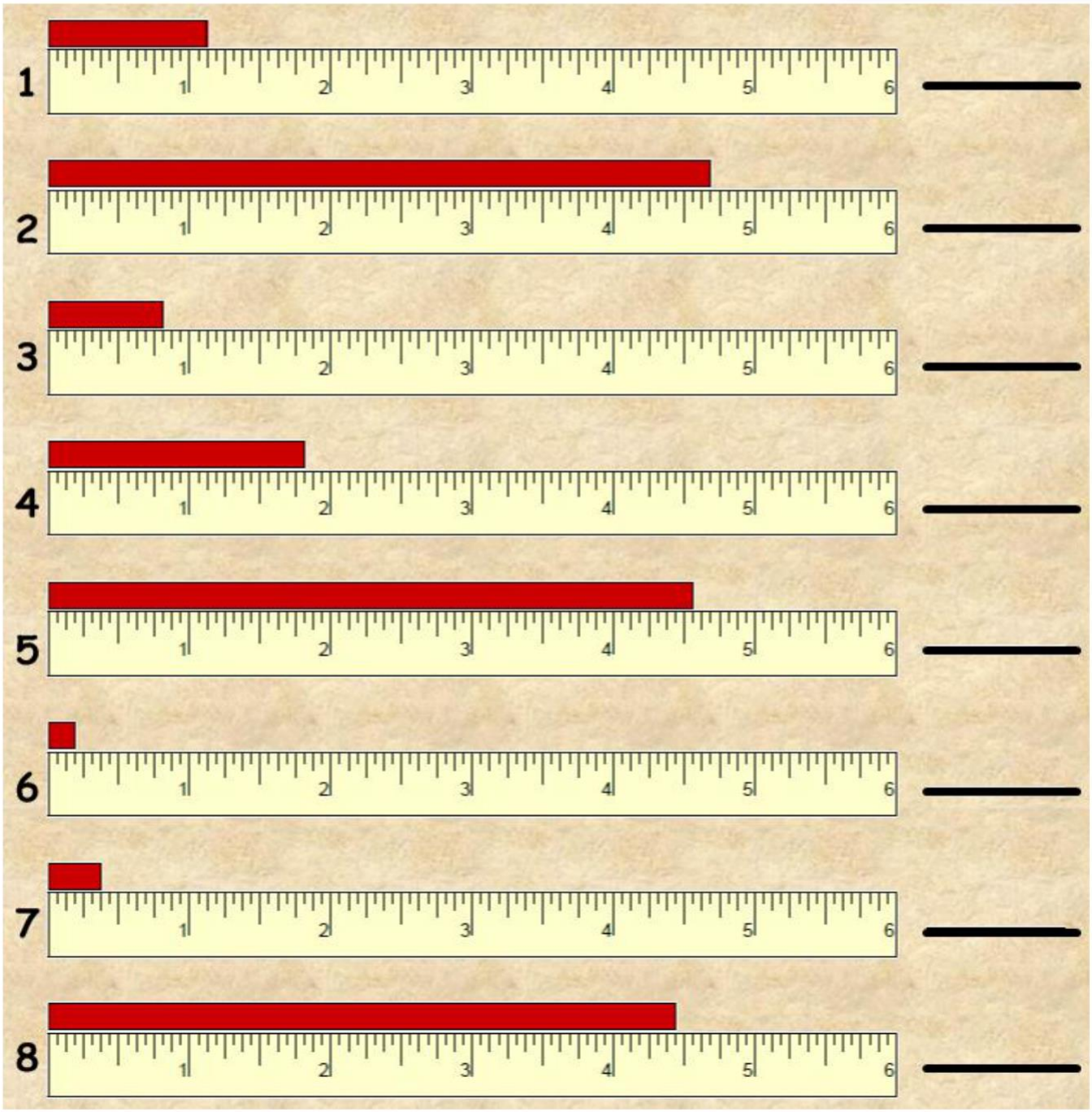

Write down the measurement of each problem
2. **1 inch – ¼ inch – 1/8 inch –1/16 inch**
3. **Scan the QR Code when done**