# Measurement on a Ruler

Lesson 3 Name _____

- Determine which measurement
- Place measurement next to the number
- Scan in the QR code when you are finished
- Inches – halves - Quarter

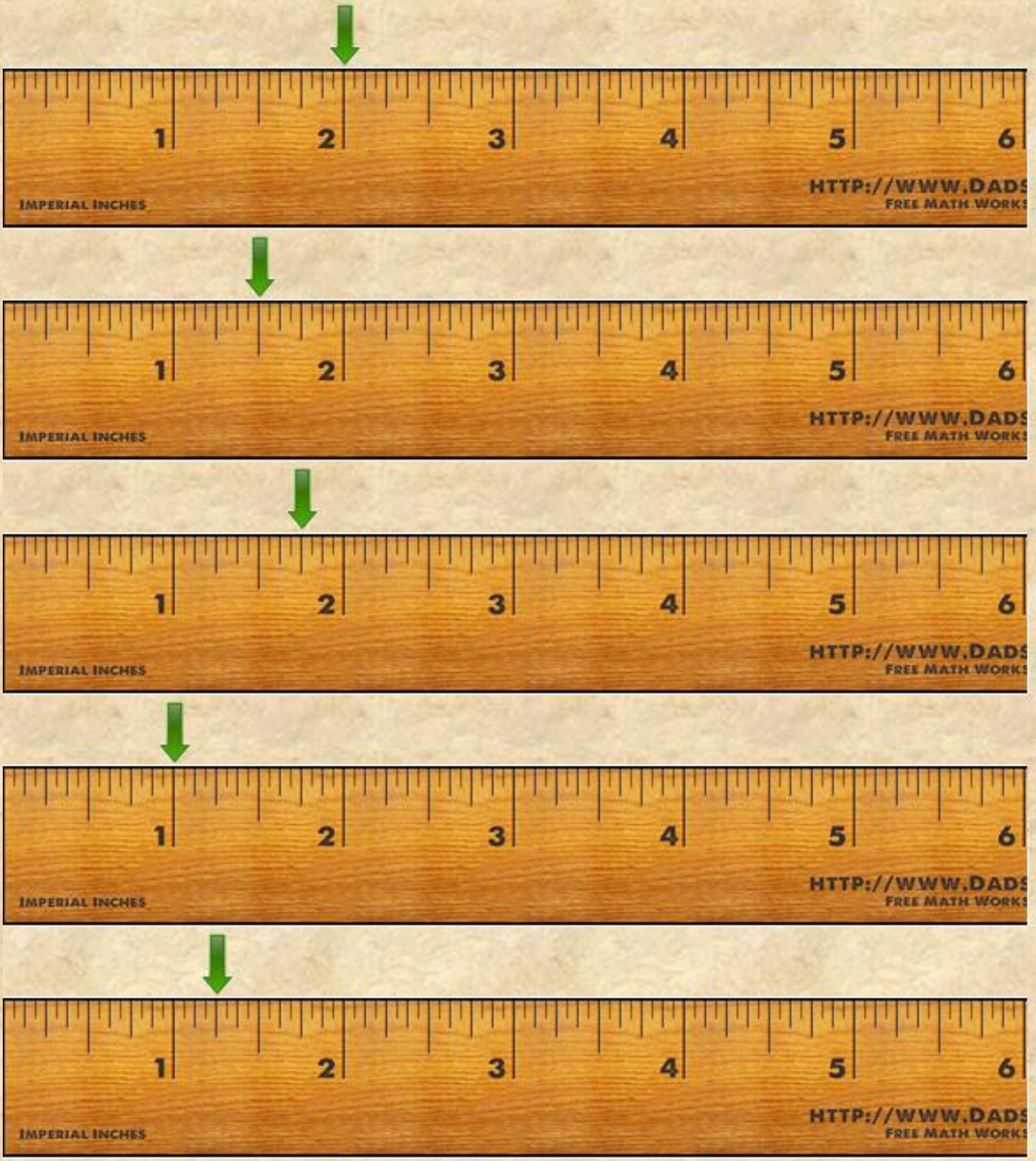


1. _____

2. _____

3. _____

4. _____

5. _____