LESSON B COUNTING THE DOTS 0 – 4

SUBTRACTION

NAME _____

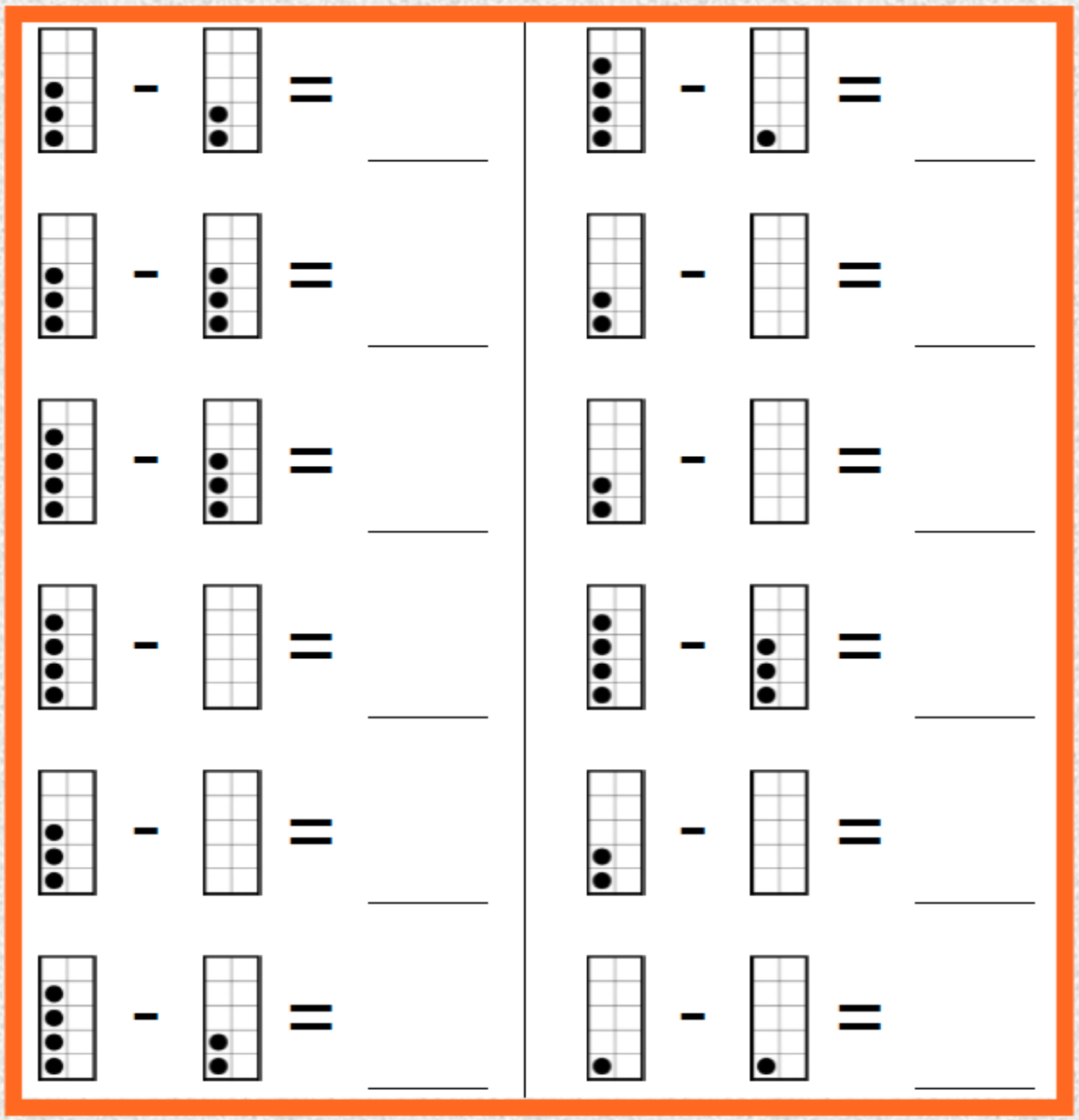

Add the dots and place the number in the Space provided. Scan the QR Code to check your answers.