Place Value 0 - 20

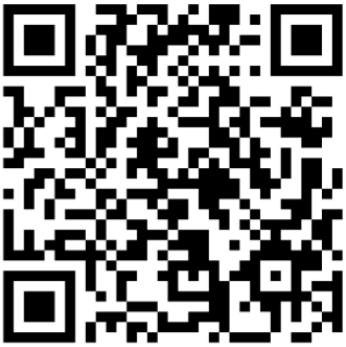

Lesson 1 Place Value Name _____

1. **Place the value of the number below each base ten block that is shown**
2. **When you are finished scan in the QR code to see if you are correct.**

1) Tens Ones

2) Tens Ones

3) Tens Ones

4) Tens Ones

5) Tens Ones

6) Tens Ones

7) Tens Ones

8) Tens Ones

9) Tens Ones

10) Tens Ones