LESSON 1 Greater Than Less Than

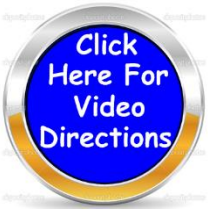

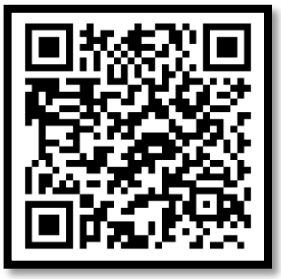

NAME _____

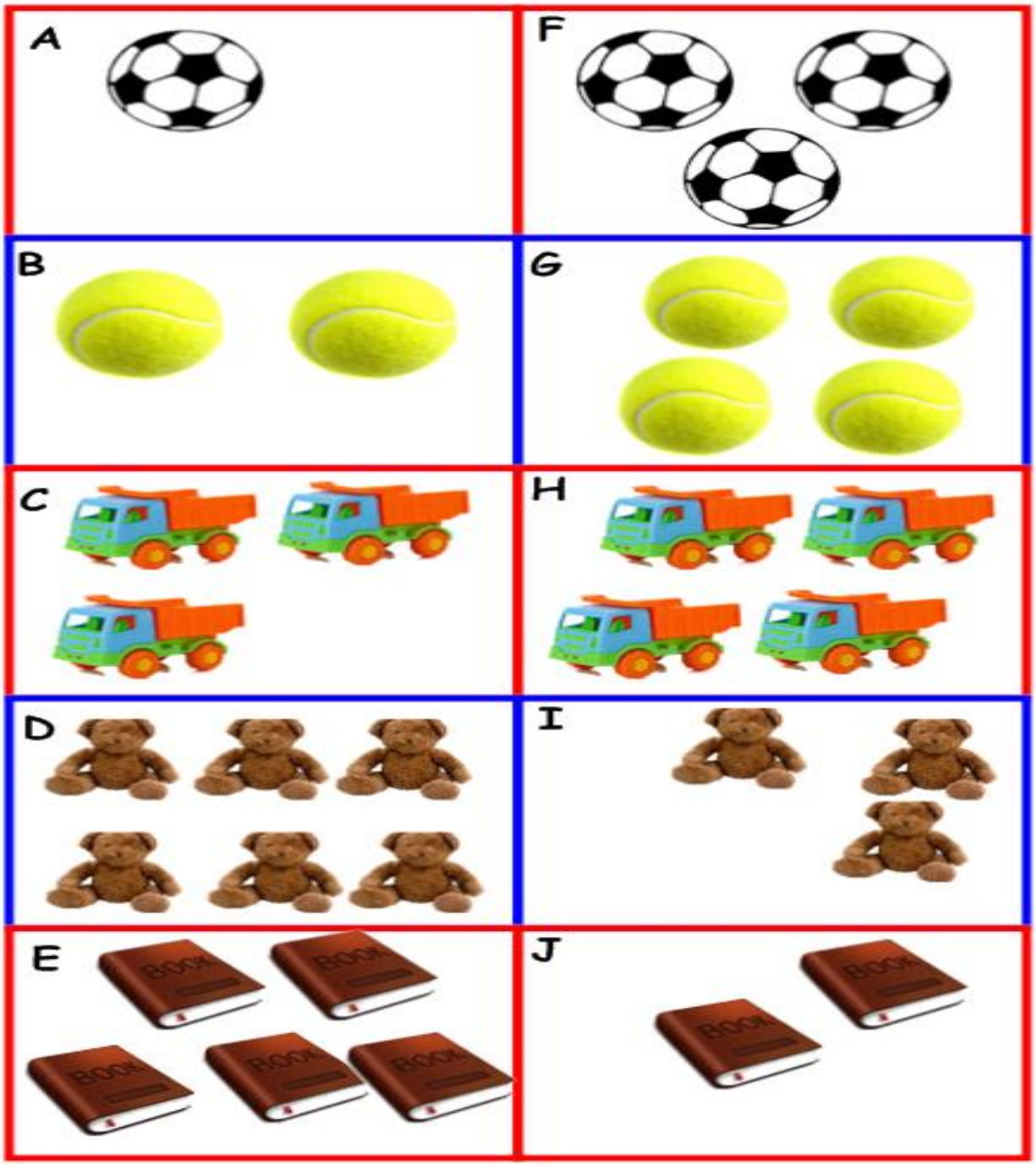

Click on the Video button or scan the QR Code OR bring the video up to check your answers. Place a circle around the groups that has more.