Name: _____LESSON 10

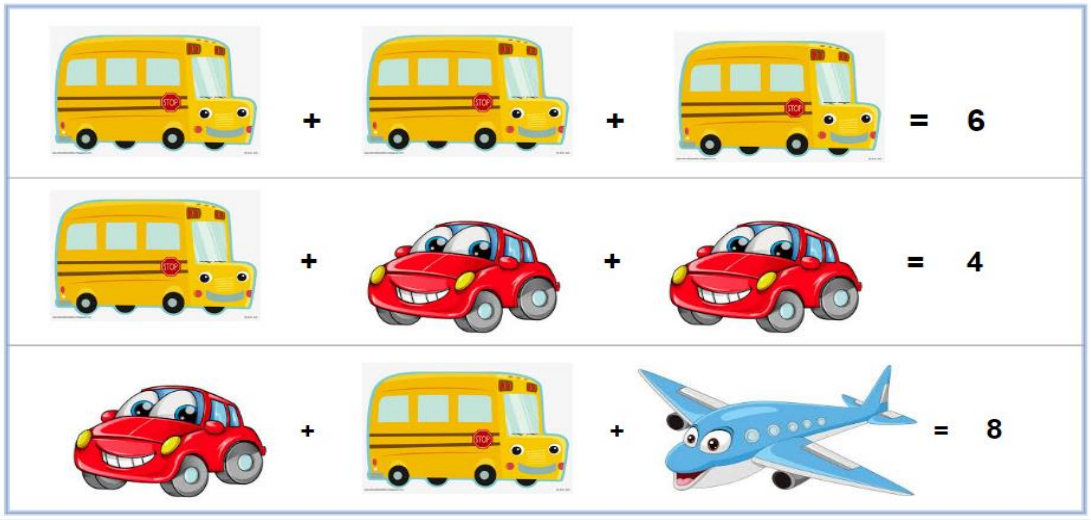

Use your math strategies to complete the Number Picture Puzzles.

What is the value of each of the following?

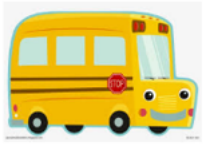 =_____ 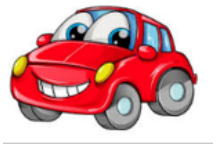 =_____ 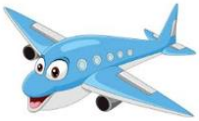 =_____

==========

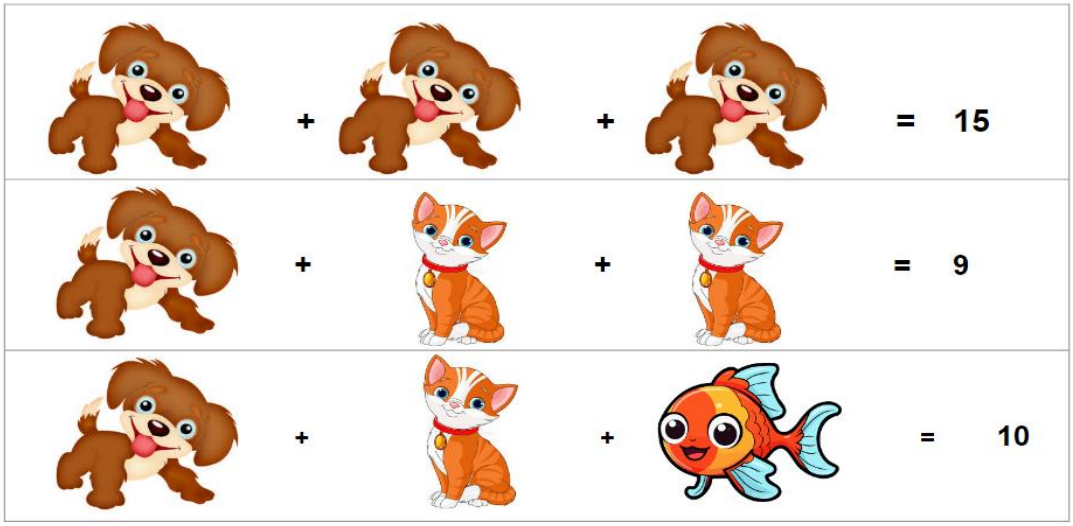

What is the value of each of the following?

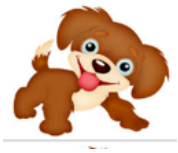 =_____ 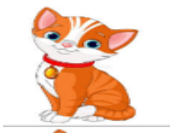 =_____ 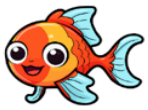 =_____