LESSON 6 PICTURE MATH NAME _____

CLICK HERE for WINDOWS or MAC VIDEO

Directions: In the space provided place the value of each object. You may click on the video to provide you with the answers

Working area

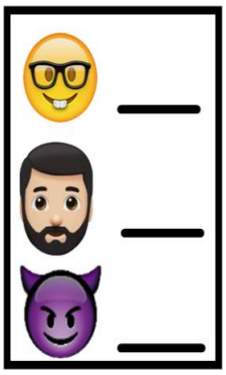

A

				70
				100
				70
60	40	80	60	

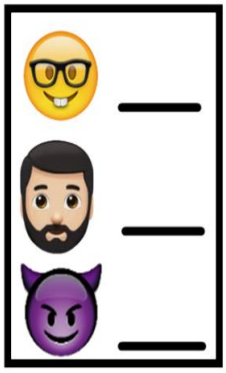

B

				135
				125
				130
95	120	75	100	

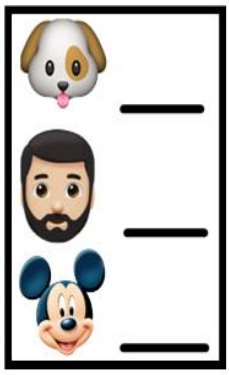

C

				65
				75
				70
75	35	35	65	

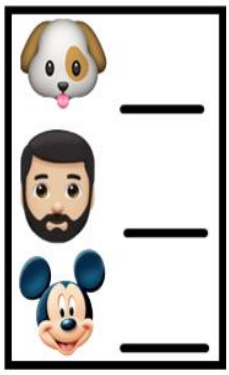

D

				150
				100
				150
100	120	90	90	