LESSON PICTURE MATH NAME _____

Directions: In the space provided place the value of each object. You may click on the video to provide you with the answers

Working area

A

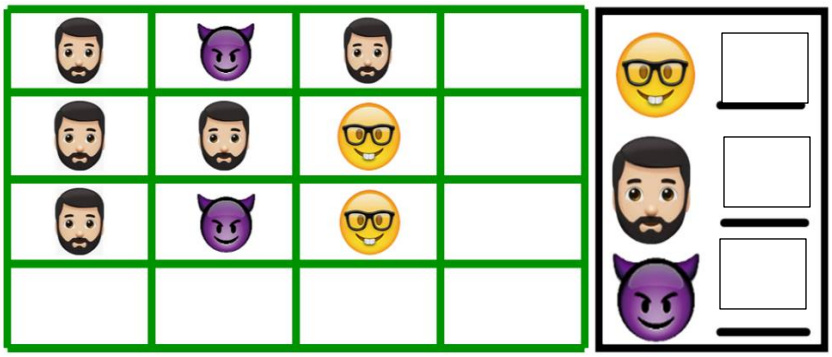

B

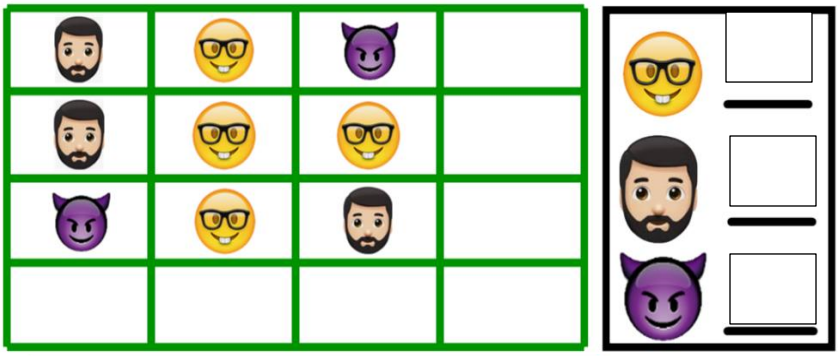

C

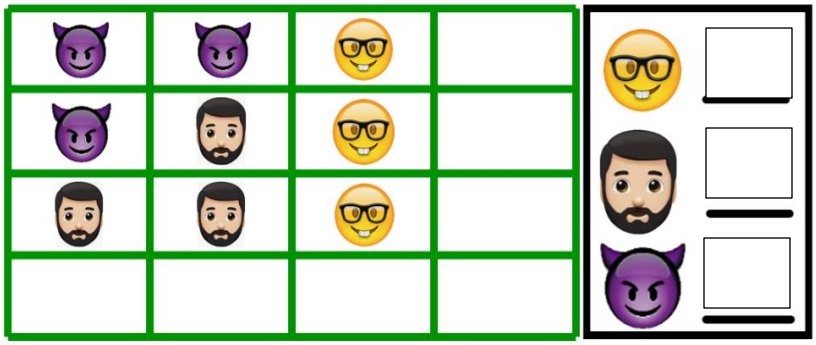

D

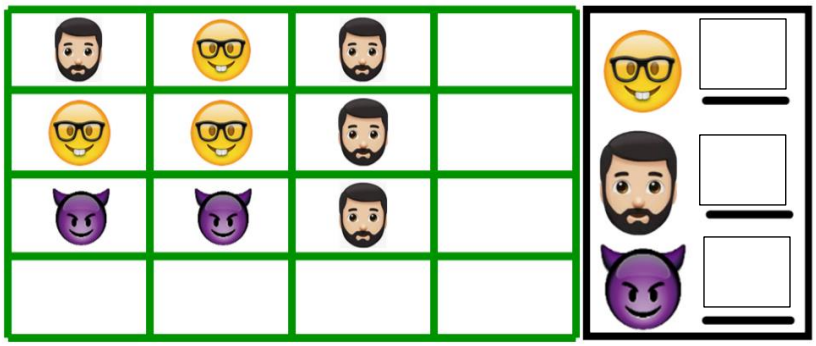