Place Value 0 - 20

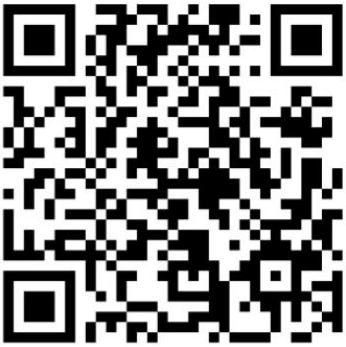

Lesson 2 Place Value Name _____

1.

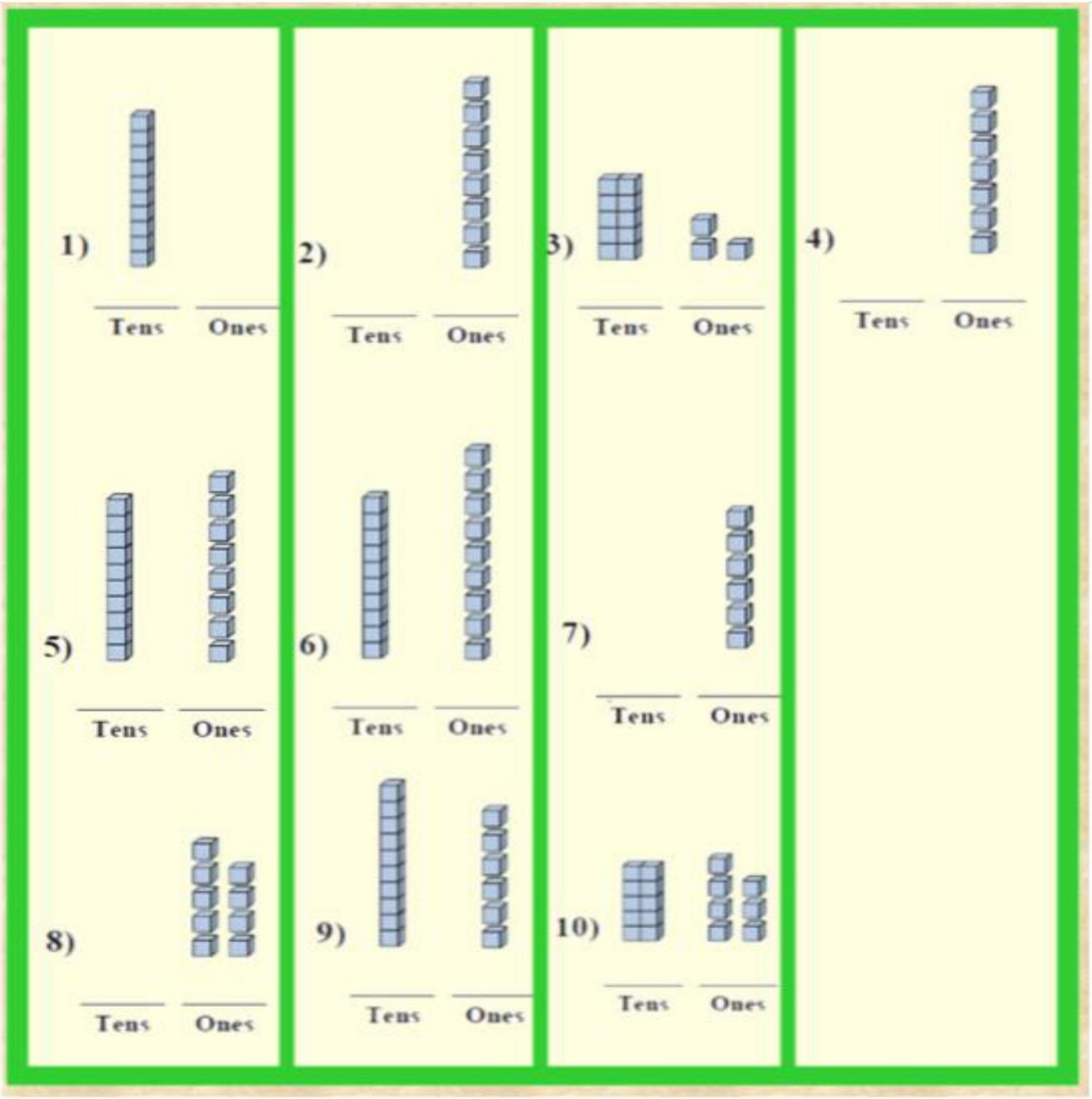

Place the value of the number below each base ten block that is shown
2. **When you are finished scan in the QR code to see if you are correct.**